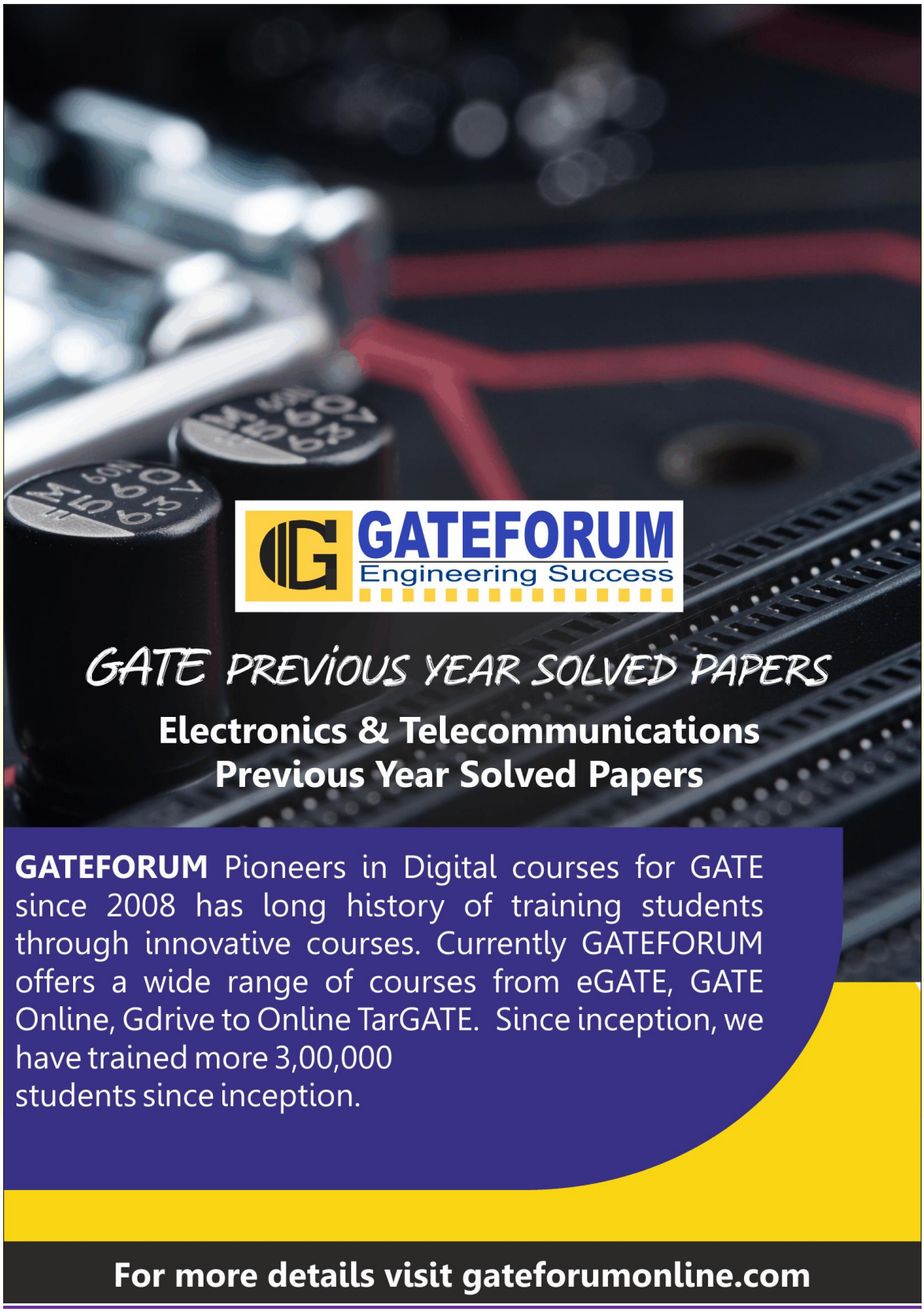

© All rights reserved by Thinkcell Learning Solutions Pvt. Ltd. No part of this booklet may be reproduced or utilized in any form without the written permission.

GENERAL APTITUDE

Q. No. 1 - 5 Carry One Mark Each

1.

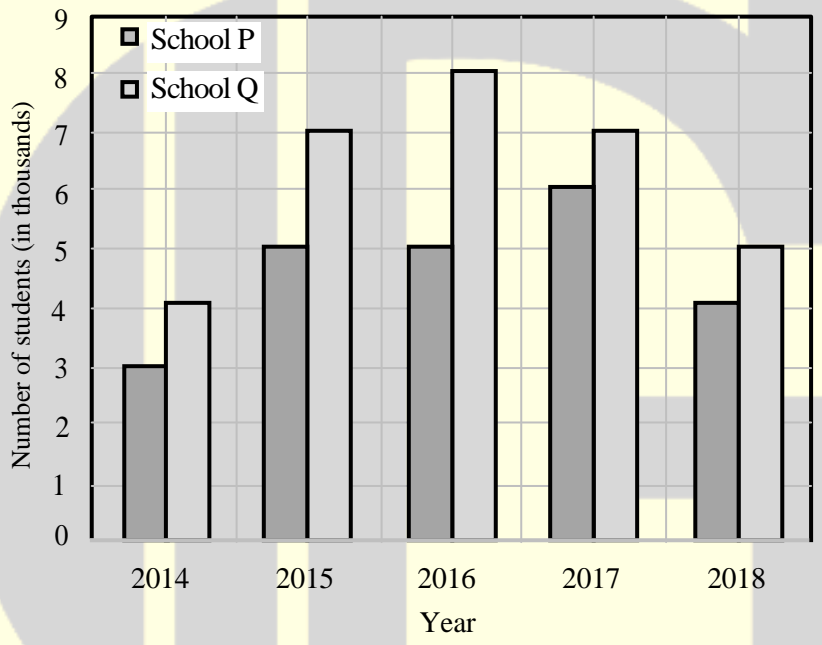

The following figure shows the data of students enrolled in 5 years (2014 to 2018) for two schools P and Q. During this period, the ratio of the average number of the students enrolled in school P to the average of the difference of the number of students enrolled in schools P and Q is_____.

(A) 23: 8 (B) 31: 23 (C) 23:31 (D) 8:23

Answer: (A)

2. It is quarter past three in your watch. The angle between the hour hand and the minute hand is _____.

(A) 0° (B) 15° (C) 22.5° (D) 7.5°

Answer: (D)

© All rights reserved by Thinkcell Learning Solutions Pvt. Ltd. No part of this booklet may be reproduced or utilized in any form without the written permission.

3. The global financial crisis in 2008 is considered to be the most serious world-wide financial crisis, which started with the sub-prime lending crisis in USA in 2007. The subprime lending crisis led to the banking crisis in 2008 with the collapse of Lehman Brothers in 2008. The sub-prime lending refers to the provision of loans to those borrowers who may have difficulties in repaying loans, and it arises because of excess liquidity following the East Asian crisis.

Which one of the following sequences shows the correct precedence as per the given passage?

(A) East Asian crisis $\rightarrow$subprime lending crisis $\rightarrow$banking crisis $\rightarrow$global financial crisis.

(B) Subprime lending crisis $\rightarrow$global financial crisis $\rightarrow$banking crisis $\rightarrow$East Asian crisis.

(C) Global financial crisis $\rightarrow$East Asian crisis $\rightarrow$banking crisis $\rightarrow$subprime lending crisis.

(D) Banking crisis $\rightarrow$subprime lending crisis $\rightarrow$global financial crisis $\rightarrow$East Asian crisis.

Answer: (A)

---

4. The Canadian constitution requires that equal importance be given to English and French.

Last year, Air Canada lost a lawsuit, and had to pay a six-figure fine to a French-speaking couple after they filed complaints about formal in-flight announcements in English lasting 15 seconds, as opposed to informal 5 second messages in French.

The French-speaking couple were upset at

(A) the English announcements being clearer than the French ones.

(B) the English announcements being longer than the French ones.

(C) equal importance being given to English and French.

(D) the in-flight announcements being made in English

Answer: (A)

---

5. A superadditive function $f(\bullet)$ satisfies the following property

$$f(x_1+x_2) \geq f(x_1)+f(x_2)$$

Which of the following functions is a superadditive function for x>1?

(A) e^x (B) e^{-x} (C) $\sqrt{x}$ (D) $1/x$

Answer: (A)

© All rights reserved by Thinkcell Learning Solutions Pvt. Ltd. No part of this booklet may be reproduced or utilized in any form without the written permission.

Q. No. 6 - 10 Carry Two Marks Each

6. Select the word that fits the analogy:

Explicit: Implicit:: Express:_____

(A) Compress (B) Suppress (C) Impress (D) Repress

Answer: (D)

7. He was not only accused of theft _____ of conspiracy.

(A) but also (B) rather (C) but even (D) rather than

Answer: (A)

8. a, b, c are real numbers. The quadratic equation $ax^2 - bx + c = 0$ has equal roots, which is β, then

(A) $\beta = \frac{b}{a}$ (B) $b^2 \neq 4ac$ (C) $\beta^3 = \frac{bc}{(2a^2)}$ (D) $\beta^2 = ac$

Answer: (D)

9.

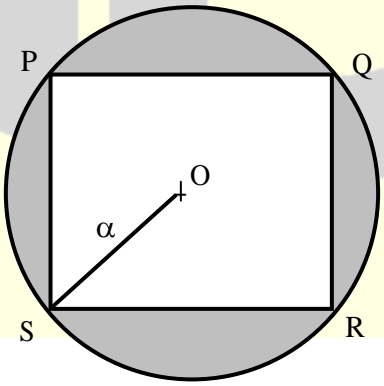

A circle with centre O is shown in the figure. A rectangle PQRS of maximum possible area is inscribed in the circle. If the radius of the circle is a, then the area of the shaded portion is_____.

(A) $\pi a^2 - 2a^2$ (B) $\pi a^2 - \sqrt{2}a^2$ (C) $\pi a^2 - 3a^2$ (D) $\pi a^2 - a^2$

Answer: (A)

© All rights reserved by Thinkcell Learning Solutions Pvt. Ltd. No part of this booklet may be reproduced or utilized in any form without the written permission.

10. The untimely loss of life is a cause of serious global concern as thousands of people get killed_____ accidents every year while many other die_____ diseases like cardio vascular disease, cancer, etc.

(A) from, from (B) during, from (C) from, of (D) in, of

Answer: (D)

ELECTRONICS AND COMMUNICATION ENGINEERING

Q. No. 1 – 25 Carry One Mark Each

1.

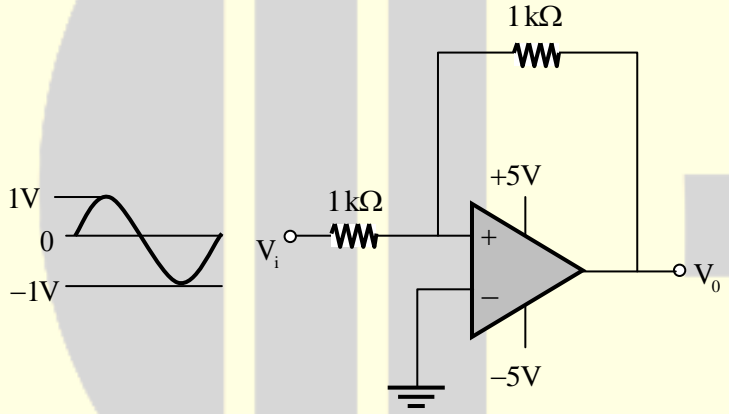

The components in the circuit shown below are ideal. If the op-amp is in positive feedback and the input voltage V_i is a sine wave of amplitude 1V, the output voltage V_0 is

(A) a non-inverted sine wave of 2V amplitude.

(B) a constant of either +5V or -5V.

(C) an inverted sine wave of 1 V amplitude.

(D) a square wave of 5 V amplitude

Answer: (B)

© All rights reserved by Thinkcell Learning Solutions Pvt. Ltd. No part of this booklet may be reproduced or utilized in any form without the written permission.

2. The partial derivative of the function

$$f(x,y,z)=e^{1-x\cos y}+xze^{-1/(1+y^2)}$$

With respect to x at the point (1, 0, e) is

(A) $\frac{1}{e}$ (B) 1 (C) –1 (D) 0

Answer: (D)

---

3. The general solution of $\frac{d^2y}{dx^2}-6\frac{dy}{dx}+9y=0$ is

(A) $y=C_1e^{3x}+C_2e^{-3x}$

(B) $y=(C_1+C_2x)e^{3x}$

(C) $y=(C_1+C_2x)e^{-3x}$

(D) $y=C_1e^{3x}$

Answer: (B)

---

4. The loop transfer function of a negative feedback system is

$$G(s)H(s)=\frac{K(s+11)}{s(s+2)(s+8)}$$

The value of K, for which the system is marginally stable, is _____.

Answer: (160)

---

5. For a vector field $\vec{A}$, which one of the following is FALSE?

(A) $\nabla\times\vec{A}$ is another vector field.

(B) $\vec{A}$ is irrotational if $\nabla^2\vec{A}=0$.

(C) $\nabla\times(\nabla\times\vec{A})=\nabla(\nabla.\vec{A})-\nabla^2\vec{A}$

(D) $\vec{A}$ is solenoidal if $\nabla.\vec{A}=0$.

Answer: (B)

© All rights reserved by Thinkcell Learning Solutions Pvt. Ltd. No part of this booklet may be reproduced or utilized in any form without the written permission.

6.

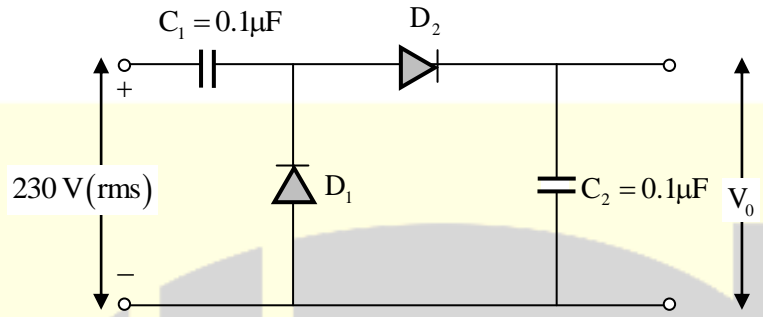

In the circuit shown below, all the components are ideal, and the input voltage is sinusoidal. The magnitude of the steady-state output V_0 **(rounded off to two decimal places)** is _____V.

Answer: (650.538)

7.

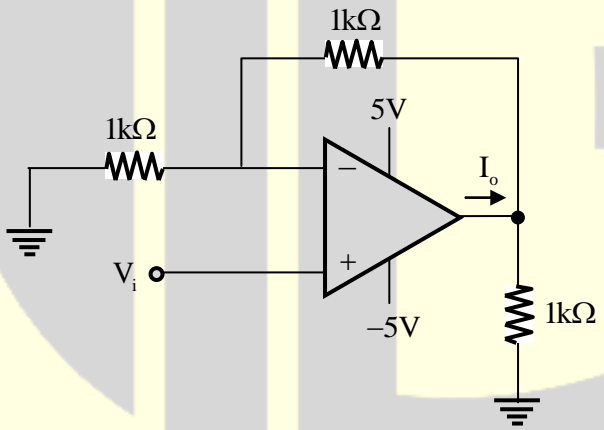

In the circuit shown below, all the components are ideal. If V_i is $+2V$, the current I_o sourced by the op-amp is _____mA.

Answer: (6)

8. A binary random variable X takes value +2 or -2. The probability $P(X=+2)=\alpha$. The value of α **(rounded off to one decimal place)**, for which the entropy of X is maximum, is _____.

Answer: (0.5)

© All rights reserved by Thinkcell Learning Solutions Pvt. Ltd. No part of this booklet may be reproduced or utilized in any form without the written permission.

9.

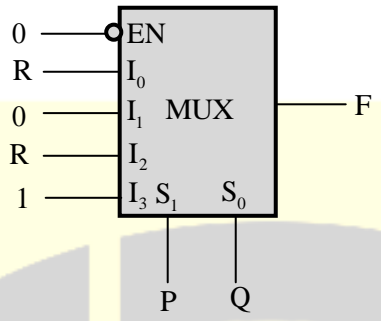

The figure below shows a multiplexer where S_1 and S_0 are the select lines, I_0 to I_3 are the input data lines, EN is the enable line, and F (P, Q, R) is the output. F is

(A) $P\bar{Q}R + \bar{P}Q$. (B) $P + Q\bar{R}$ (C) $\bar{Q} + PR$ (D) $PQ + \bar{Q}R$

Answer: (D) **Click here to watch video explanation**

10. Which one of the following pole-zero plots corresponds to the transfer function of an LTI system characterized by the input-output difference equation given below?

$$y[n] = \sum_{k=0}^{3} (-1)^k x[n-k]$$

(A)

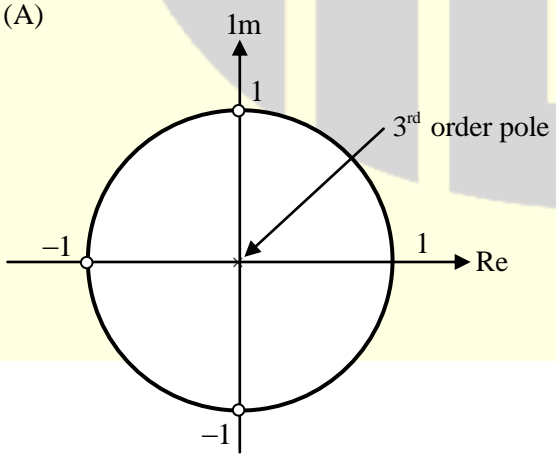

(B)

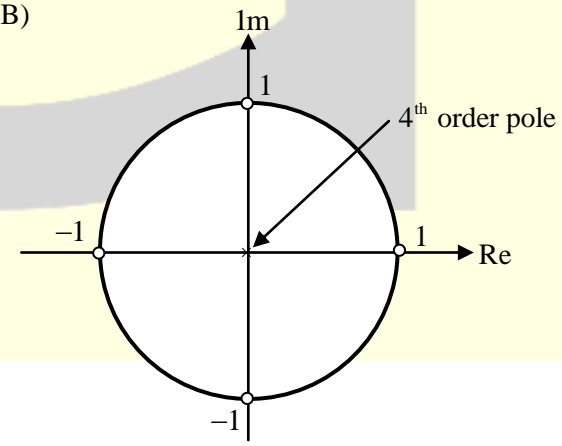

© All rights reserved by Thinkcell Learning Solutions Pvt. Ltd. No part of this booklet may be reproduced or utilized in any form without the written permission.

(C)

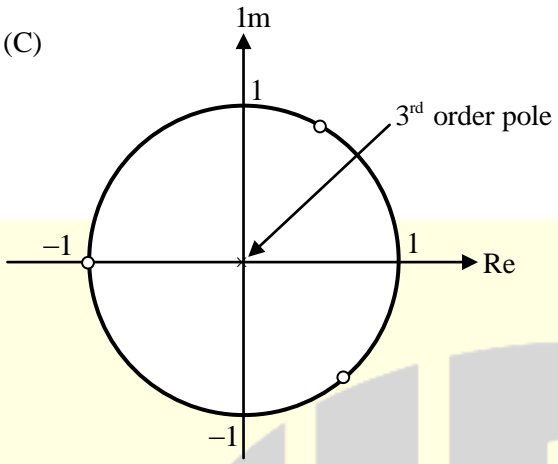

(D)

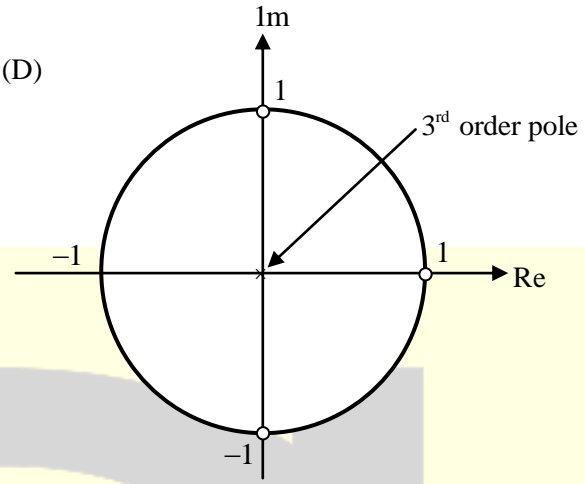

Answer: (D) **Click here to watch video explanation**

11. A transmission line of length $3\lambda/4$ and having a characteristic impedance of 50Ω is terminated with a load of 400Ω. The impedance **(rounded off to two decimal places)** seen at the input end of the transmission line is_____ Ω.

Answer: (6.25) **Click here to watch video explanation**

12. A single crystal intrinsic semiconductor is at a temperature of 300K with effective density of states for holes twice that of electrons. The thermal voltage is 26 mV.

The intrinsic Fermi level is shifted from mid-bandgap energy level by

(A) 9.01 meV (B) 18.02 meV (C) 13.45 meV (D) 26.90 meV

Answer: (A)

13. In an 8085 microprocessor, the number of address lines required to access a 16 K byte memory bank is _____.

Answer: (14)

© All rights reserved by Thinkcell Learning Solutions Pvt. Ltd. No part of this booklet may be reproduced or utilized in any form without the written permission.

14. The random variable

$$Y = \int_{-\infty}^{\infty} W(t)\phi(t)dt, \text{ where } \phi(t) = \begin{cases} 1; & 5 \le t \le 7 \\ 0; & \text{otherwise} \end{cases}$$

And W (t) is a real white Gaussian noise process with two-sided power spectral density $S_w(f) = 3\,W/Hz$, for all f. The variance of Y is _____.

Answer: (6)

---

15. A digital communication system transmits a block of N bits. The probability of error in decoding a bit is α. The error event of each bit is independent of the error events of the other bits. The received block is declared erroneous if at least one of its bits is decoded wrongly. The probability that the received block is erroneous is

(A) $N(1-\alpha)$ (B) $1-\alpha^N$ (C) $1-(1-\alpha)^N$ (D) α^N

Answer: (C)

---

16. A 10-bit D/A converter is calibrated over the full range from 0 to 10 V. If the input to the D/A converter is 13A (in hex), the output **(rounded off to three decimal places)** is _____V.

Answer: (3.066) Click here to watch video explanation

17.

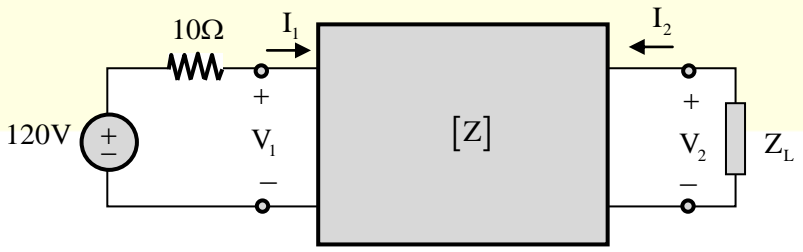

In the given circuit, the two-port network has the impedance matrix $[Z] = \begin{bmatrix} 40 & 60 \\ 60 & 120 \end{bmatrix}$. The value of Z_L for which maximum power is transferred to the load is _____Ω.

Answer: (48) Click here to watch video explanation

© All rights reserved by Thinkcell Learning Solutions Pvt. Ltd. No part of this booklet may be reproduced or utilized in any form without the written permission.

18. The output y[n] of a discrete-time system for an input x[n] is

$$y[n] = \max_{-\infty \le k \le n} |x[k].|$$

The unit impulse response of the system is

(A) unit step signal u [n].

(B) unit impulse signal $\delta[n]$.

(C) 1 for all n.

(D) 0 for all n.

Answer: (A)

Click here to watch video explanation

19. If $v_1, v_2, ..., v_6$ are six vectors in R^4, which one of the following statements is FALSE?

(A) If $\{v_1, v_3, v_5, v_6\}$ spans R^4, then it forms a basis for R^4.

(B) Any four of these vectors form a basis for R^4.

(C) These vectors are not linearly independent.

(D) It is not necessary that these vectors span R^4.

Answer: (B)

20.

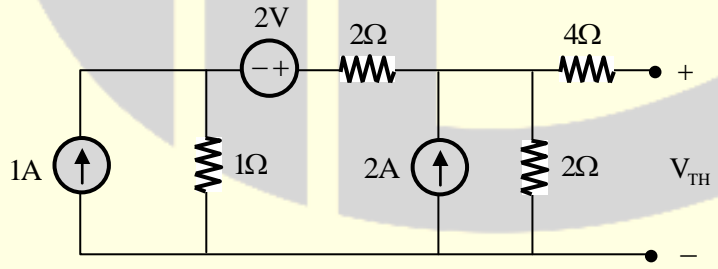

In the circuit shown below, the Thevenin voltage V_{TH} is

(A) 4.5V

(B) 2.4V

(C) 3.6V

(D) 2.8V

Answer: (C)

Click here to watch video explanation

© All rights reserved by Thinkcell Learning Solutions Pvt. Ltd. No part of this booklet may be reproduced or utilized in any form without the written permission.

21.

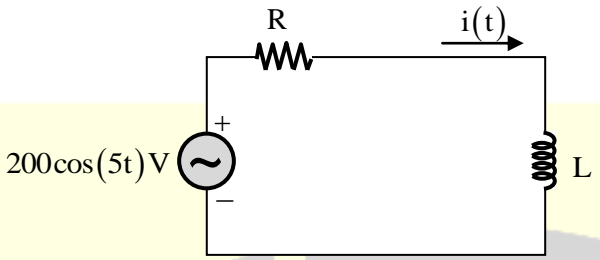

The current in the RL-circuit shown below is $i(t) = 10\cos(5t - \pi/4)$ A.

The value of the inductor **(rounded off to two decimal places)** is _____H.

Answer: (2.82) Click here to watch video explanation

22. The impedances $Z = jX$, for all X in the range $(-\infty, \infty)$, map to the Smith chart as

(A) a line passing through the centre of the chart.

(B) a point at the centre of the chart.

(C) a circle of radius 0.5 with centre at (0.5,0).

(D) a circle of radius 1 with centre at (0, 0).

Answer: (D) Click here to watch video explanation

23. Consider the recombination process via bulk traps in a forward biased pn homojunciton diode. The maximum recombination rate is $U_{max.}$ If the electron and the hole capture cross-sections are equal, which one of the following if FALSE?

(A) With all other parameters unchanged, U_{max} decreases if the intrinsic carrier density is reduced.

(B) U_{max} depends exponentially on the applied bias.

(C) With all other parameters unchanged, U_{max} increases if the thermal velocity of the carriers increases.

(D) U_{max} occurs at the edges of the depletion region in the device

Answer: (D)

© All rights reserved by Thinkcell Learning Solutions Pvt. Ltd. No part of this booklet may be reproduced or utilized in any form without the written permission.

24. The two sides of a fair coin are labelled as 0 and 1. The coin is tossed two times independently. Let M and N denote the labels corresponding to the outcomes of those tosses. For a random variable X, defined as X=min (M,N) , the expected value E(X) **(rounded off to two decimal places)** is _____.

Answer: (0.25)

25.

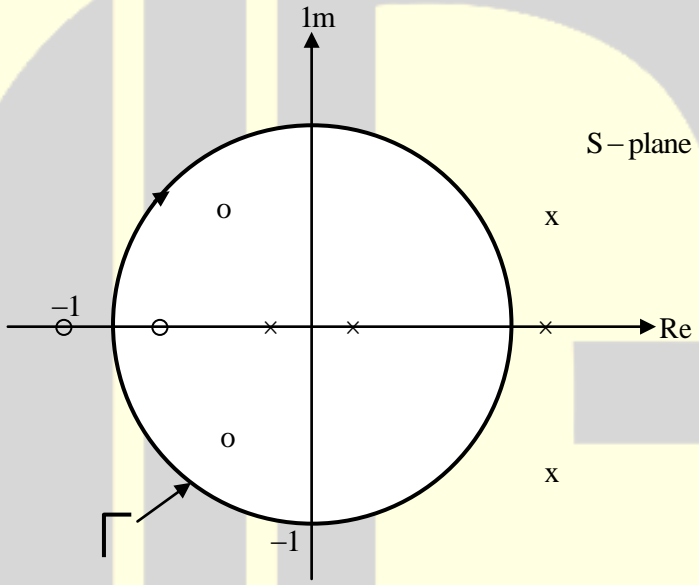

The pole-zero map of a rational function G(s) is shown below. When the closed contour Γ is mapped into the G(s)- plane, then the mapping encircles

(A) the point -1+j0 of the G(s)-plane once in the clockwise direction.

(B) the point -1+j0 of the G(s)-plane once in the counter-clockwise direction.

(C) the origin of the G(s)-plane once in the clockwise direction

(D) the origin of the G(s)-plane once in the counter-clockwise direction.

Answer: (C) Click here to watch video explanation

© All rights reserved by Thinkcell Learning Solutions Pvt. Ltd. No part of this booklet may be reproduced or utilized in any form without the written permission.

GATEFORUM
Engineering Success

GATE REFRESHER COURSE

Electronics & Telecommunications Engineering

GATEFORUM Pioneers in Digital courses for GATE since 2008 offers **GATE refresher course** giving you access to video solutions for previous 11 years GATE questions and Topic-wise formula Compendium (Handbook).

Enroll now and get 20% discount use Promo Code GATEPAPERS

For more details visit gateforumonline.com

© All rights reserved by Thinkcell Learning Solutions Pvt. Ltd. No part of this booklet may be reproduced or utilized in any form without the written permission.

Q. No. 26 - 55 Carry Two Marks Each

26.

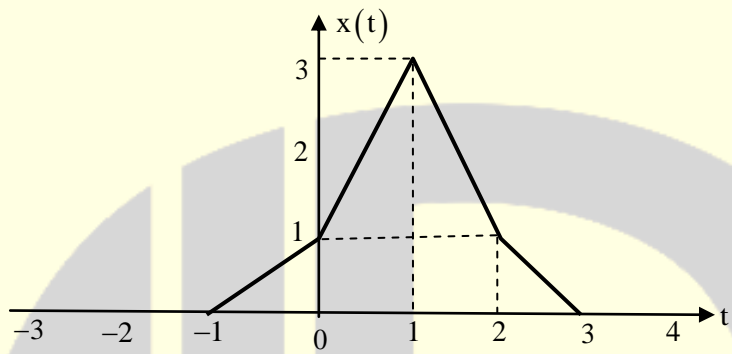

$X(\omega)$ is the Fourier transform of x(t) shown below. The value of $\int_{-\infty}^{\infty}|X(\omega)|^2 d\omega$ **(rounded off to two decimal places)** is_____.

Answer: **(58.61)** **Click here to watch video explanation**

27.

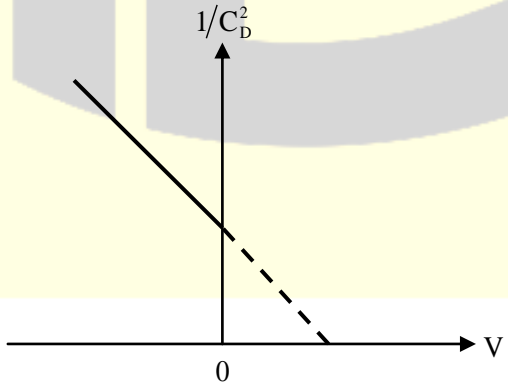

A one-sided abrupt pn junction diode has a depletion capacitance C_D of 50 pF at a reverse bias of 0.2V. The plot of $1/C_D^2$ versus the applied voltage V for this diode is a straight line as shown in the figure below. The slope of the plot is _____$\times 10^{20}$ $F^{-2}V^{-1}$.

(A) –3.8 (B) –1.2 (C) –5.7 (D) –0.4

Answer: **(*)**

© All rights reserved by Thinkcell Learning Solutions Pvt. Ltd. No part of this booklet may be reproduced or utilized in any form without the written permission.

28.

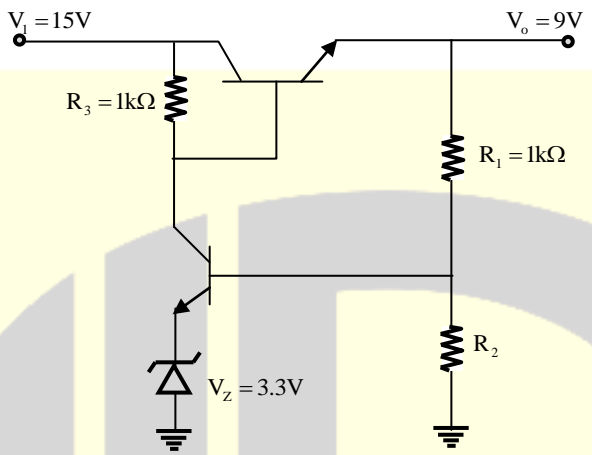

In the voltage regulator shown below, V_I is the unregulated input at 15V. Assume $V_{BE} = 0.7V$ and the base current is negligible for both the BJTs. If the regulated output V_o is 9V, the value of R_2 is _____Ω.

Answer: **(800)**

29.

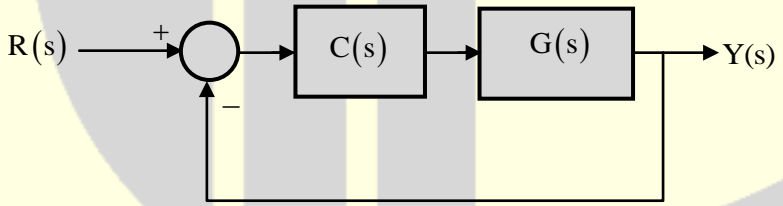

Consider the following closed loop control system

where $G(s) = \frac{1}{s(s+1)}$ and $C(s) = K\frac{s+1}{s+3}$ If the steady state error for a unit ramp input is 0.1, then the value of K is _____.

Answer: **(30)** **Click here to watch video explanation**

© All rights reserved by Thinkcell Learning Solutions Pvt. Ltd. No part of this booklet may be reproduced or utilized in any form without the written permission.

30.

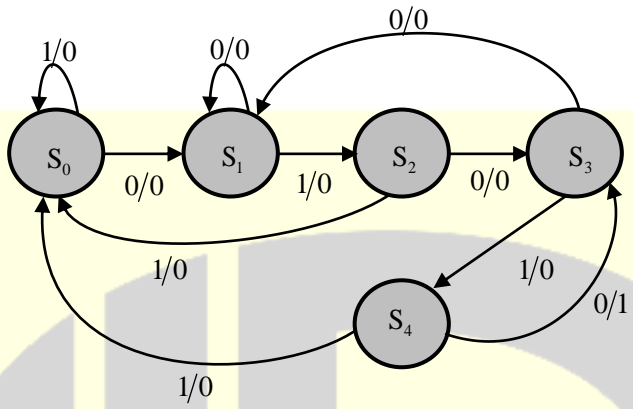

The state diagram of a sequence detector is shown below. State S_0 is the initial state of the sequence detector. If the output is 1, then

(A) the sequence 01010 is detected

(B) the sequence 01110 is detected.

(C) the sequence 01001 is detected

(D) the sequence 01011 is detected

Answer: (A) Click here to watch video explanation

31. The characteristic equation of a system is

$$s^3 + 3s^2 + (K+2)s + 3K = 0$$

In the root locus plot for the given system, as K varies from 0 to ∞, the break-away or break-in point(s) lie within

(A) $(-\infty, -3)$ (B) $(-3, -2)$ (C) $(-1, 0)$ (D) $(-2, -1)$

Answer: (C) Click here to watch video explanation

© All rights reserved by Thinkcell Learning Solutions Pvt. Ltd. No part of this booklet may be reproduced or utilized in any form without the written permission.

32.

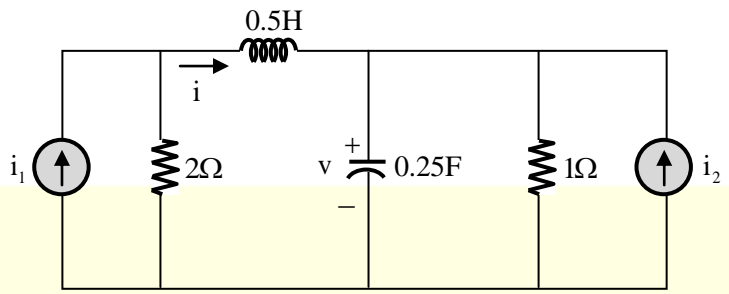

For the given circuit, which one of the following is the correct state equation?

(A) $\frac{d}{dt}\begin{bmatrix} v \\ i \end{bmatrix} = \begin{bmatrix} -4 & -4 \\ -2 & 4 \end{bmatrix}\begin{bmatrix} v \\ i \end{bmatrix} + \begin{bmatrix} 4 & 4 \\ 0 & 4 \end{bmatrix}\begin{bmatrix} i_1 \\ i_2 \end{bmatrix}$

(B) $\frac{d}{dt}\begin{bmatrix} v \\ i \end{bmatrix} = \begin{bmatrix} -4 & -4 \\ -2 & -4 \end{bmatrix}\begin{bmatrix} v \\ i \end{bmatrix} + \begin{bmatrix} 4 & 0 \\ 0 & 4 \end{bmatrix}\begin{bmatrix} i_1 \\ i_2 \end{bmatrix}$

(C) $\frac{d}{dt}\begin{bmatrix} v \\ i \end{bmatrix} = \begin{bmatrix} -4 & 4 \\ -2 & -4 \end{bmatrix}\begin{bmatrix} v \\ i \end{bmatrix} + \begin{bmatrix} 0 & 4 \\ 4 & 0 \end{bmatrix}\begin{bmatrix} i_1 \\ i_2 \end{bmatrix}$

(D) $\frac{d}{dt}\begin{bmatrix} v \\ i \end{bmatrix} = \begin{bmatrix} 4 & -4 \\ -2 & -4 \end{bmatrix}\begin{bmatrix} v \\ i \end{bmatrix} + \begin{bmatrix} 0 & 4 \\ 4 & 4 \end{bmatrix}\begin{bmatrix} i_1 \\ i_2 \end{bmatrix}$

Answer: (C) Click here to watch video explanation

33.

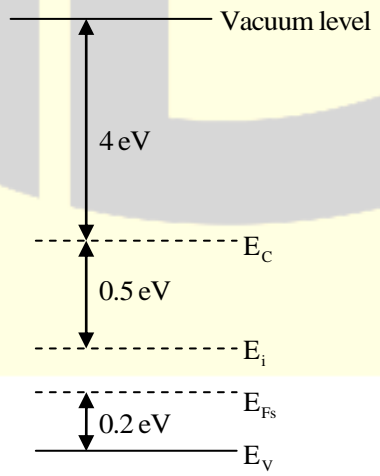

The band diagram of a p-type semiconductor with a band-gap of 1 eV is shown.

Using this semiconductor, a MOS capacitor having V_{TH} of $-0.16V$, C'_{ox} of $100\,nF/cm^2$ and a metal work function of 3.87 eV is fabricated. There is no charge within the oxide. If the voltage across the capacitor is V_{TH}, the magnitude of depletion charge per unit area $(in\ C/cm^2)$ is

(A) 0.93×10^{-8} (B) 1.41×10^{-8} (C) 0.52×10^{-8} (D) 1.70×10^{-8}

Answer: (D)

© All rights reserved by Thinkcell Learning Solutions Pvt. Ltd. No part of this booklet may be reproduced or utilized in any form without the written permission.

34.

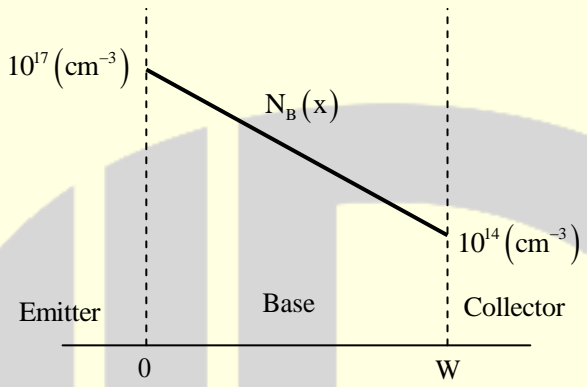

The base of an npn BJT T1 has a linear doping profile $N_B(x)$ has shown below.

The base of another npn BJT T2 has a uniform doping N_B of 10^{17} cm^{-3}. All other parameters are identical for both the devices. Assuming that the hole density profile is the same as that of doping, the common-emitter current gain of T2 is

(A) approximately 2.0 times that of T1

(B) approximately 2.5 times that of T1

(C) approximately 0.3 times that of T1

(D) approximately 0.7 times that of T1

Answer: (A)

---

35. A finite duration discrete-time signal x[n] is obtained by sampling the continuous-time signal $x(t)=\cos(200\pi t)$ at sampling instants $t=n/400$, n=0.1,….,7. The 8-point discrete Fourier transform (DFT) of x[n] is defined as

$$X[k]=\sum_{n=0}^{7}x[n]e^{-j\frac{\pi kn}{4}}, \quad k=0,1,...,7.$$

Which one of the following statements is TRUE?

(A) Only X[3] and X[5] are non-zero

(B) Only X[4] is non-zero.

(C) Only X[2] and X[6] are non-zero

(D) All X[k] are non-zero.

Answer: (C) Click here to watch video explanation

© All rights reserved by Thinkcell Learning Solutions Pvt. Ltd. No part of this booklet may be reproduced or utilized in any form without the written permission.

36.

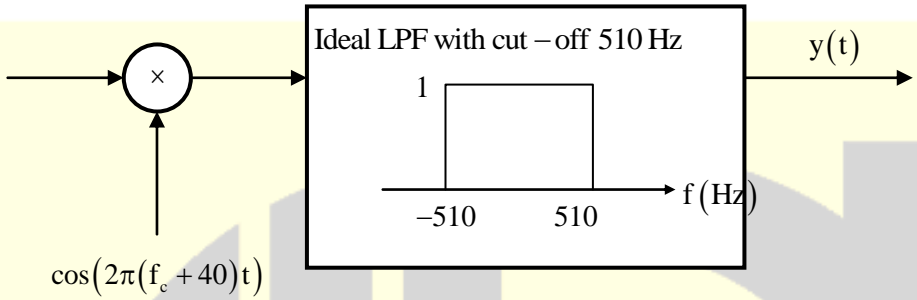

For the modulated signal x(t) = $m(t)\cos(2\pi f_c t)$, the message signal $m(t) = 4\cos(1000\pi t)$ and the carrier frequency f_c is 1MHz, The signal x(t) is passed through a demodulator, as shown in the figure below. The output y(t) of the demodulator is

(A) $\cos(920\pi t)$ (B) $\cos(460\pi t)$ (C) $\cos(1000\pi t)$ (D) $\cos(540\pi t)$

Answer: (A)

---

37. Consider the following system of linear equations

$x_1 + 2x_2 = b_1;\ 2x_1 + 4x_2 = b_2;\ 3x_1 + 7x_2 = b_3;\ 3x_1 + 9x_2 = b_4$

Which one of the following conditions ensures that a solution exists for the above system?

(A) $b_3 = 2b_1$ and $3b_1 - 6b_3 + b_4 = 0$ (B) $b_3 = 2b_1$ and $6b_1 - 3b_3 + b_4 = 0$

(C) $b_2 = 2b_1$ and $3b_1 - 6b_3 + b_4 = 0$ (D) $b_2 = 2b_1$ and $6b_1 - 3b_3 + b_4 = 0$

Answer: (D)

---

38. The magnetic field of a uniform plane wave in vacuum is given by

$\vec{H}(x,y,z,t) = (\hat{a}_x + 2\hat{a}_y + b\hat{a}_z)\cos(\omega t + 3x - y - z).$

The value of b is _____.

Answer: (1) Click here to watch video explanation

© All rights reserved by Thinkcell Learning Solutions Pvt. Ltd. No part of this booklet may be reproduced or utilized in any form without the written permission.

39.

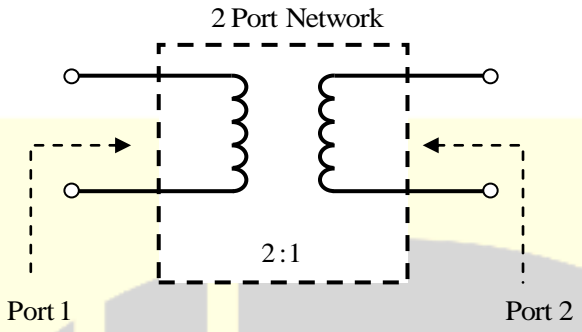

For a 2-port network consisting of an ideal lossless transformer, the parameter S_{21} **(rounded off to two decimal places)** for a reference impedance of $10\,\Omega$, is _____.

Answer: **(0.8)** **Click here to watch video explanation**

40. P, Q and R are the decimal integers corresponding to the 4-bit binary number 1100 considered in signed magnitude, 1's complement, and 2's complement representations, respectively. The 6-bit 2's complement representation of (P+Q+R) is

(A) 110101 (B) 111001 (C) 110010 (D) 111101

Answer: **(A)** **Click here to watch video explanation**

41.

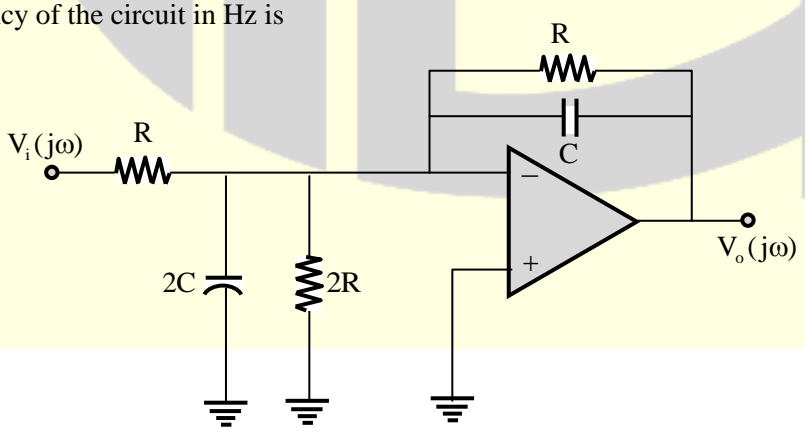

The components in the circuit given below are ideal. If $R = 2k\Omega$ and $C = 1\,\mu F$, the -3 dB cut-off frequency of the circuit in Hz is

(A) 79.58 (B) 34.46 (C) 14.92 (D) 59.68

Answer: **(A)**

© All rights reserved by Thinkcell Learning Solutions Pvt. Ltd. No part of this booklet may be reproduced or utilized in any form without the written permission.

42.

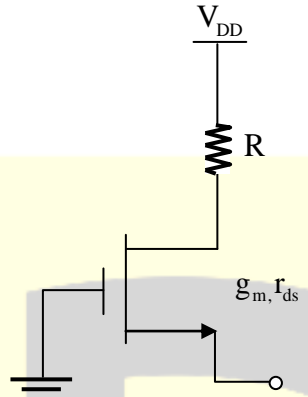

Using the incremental low frequency small-signal model of the MOS device, the Norton equivalent resistance of the following circuit is

(A) $\dfrac{r_{ds}+R}{1+g_m r_{ds}}$

(B) $r_{ds}+R+g_m r_{ds} R$

(C) $r_{ds}+\dfrac{1}{g_m}+R$

(D) $r_{ds}+R$

Answer: (A)

43.

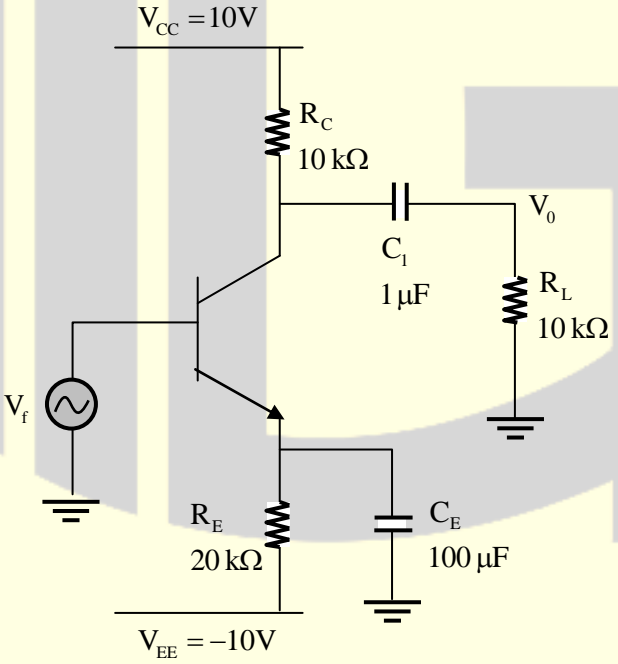

For the BJT in the amplifier shown below, $V_{BE}=0.7V, kT/q=26\text{ mV}$. Assume that BJT output resistance (r_o) is very high and the base current is negligible.

The capacitors are also assumed to be short circuited at signal frequencies. The input V_i is direct coupled. The low frequency voltage gain v_0/v_i of the amplifier is

(A) -178.85 (B) -128.21 (C) -256.42 (D) -89.42

Answer: (D)

© All rights reserved by Thinkcell Learning Solutions Pvt. Ltd. No part of this booklet may be reproduced or utilized in any form without the written permission.

44. In a digital communication system, a symbol S randomly chosen from the set $\{s_1, s_2, s_3, s_4\}$ is transmitted. It is given that $s_1 = -3, s_2 = -1, s_3 = +1$ and $s_4 = +2$. The received symbol is $T = S + W$. W is a zero-mean unit-variance Gaussian random variable and is independent of S. P_i is the conditional probability of symbol error for the maximum likelihood (ML) decoding when the transmitted symbol $S = s_i$. The index if for which the conditional symbol error probability P_i is the highest is _____.

Answer: (3)

---

45. Which one of the following options contains two solutions of the differential equation $\frac{dy}{dx} = (y-1)x$?

(A) $\ln|y-1| = 2x^2 + C$ and $y = 1$

(B) $\ln|y-1| = 2x^2 + C$ and $y = -1$

(C) $\ln|y-1| = 0.5x^2 + C$ and $y = 1$

(D) $\ln|y-1| = 0.5x^2 + C$ and $y = -1$

Answer: (C)

46.

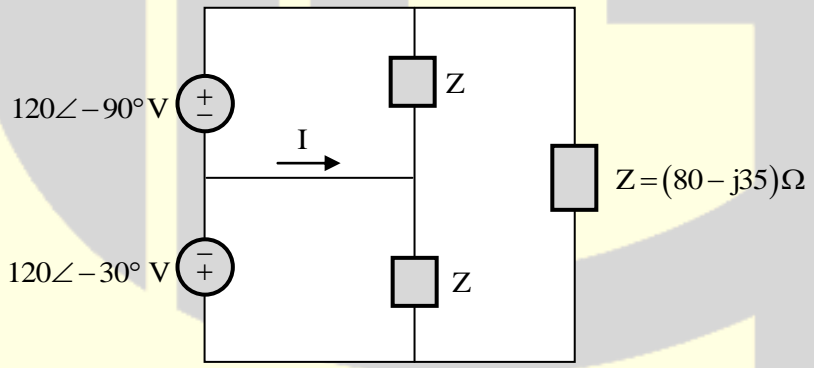

The current I in the given network is

(A) $2.38\angle -23.63°$ A.

(B) $2.38\angle 143.63°$A

(C) $2.38\angle -96.37°$A

(D) 0A.

Answer: (B) Click here to watch video explanation

© All rights reserved by Thinkcell Learning Solutions Pvt. Ltd. No part of this booklet may be reproduced or utilized in any form without the written permission.

47. A system with transfer function $G(s)=\frac{1}{(s+1)(s+a)}, a>0$ is subjected on an input 5cos 3t. The steady state output of the system is $\frac{1}{\sqrt{10}}\cos(3t-1.892)$. The value of a is _____.

Answer: (4) Click here to watch video explanation

48.

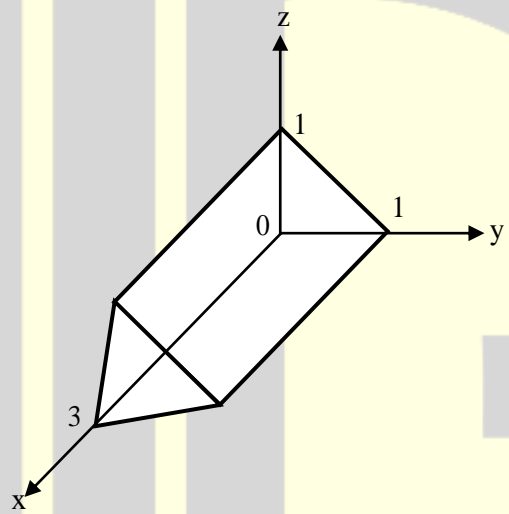

For the solid S shown below, the value of $\iiint_S x\,dx\,dy\,dz$ **(rounded off to two decimal places)** is_____.

Answer: (2.25)

49. A pn junction solar cell of area $1.0\ cm^2$, illuminated uniformly with $100\ mW\ cm^{-2}$, has the following parameters: Efficiency = 15%, open circuit voltage =0.7V, fill factor = 0.8, and thickness $=200\mu m$. The charge of an electron is $1.6\times10^{-9}C$. The average optical generation rate $(in\ cm^{-3}s^{-1})$ is

(A) 1.04×10^{19} (B) 0.84×10^{19} (C) 5.57×10^{19} (D) 83.60×10^{19}

Answer: (B)

© All rights reserved by Thinkcell Learning Solutions Pvt. Ltd. No part of this booklet may be reproduced or utilized in any form without the written permission.

50.

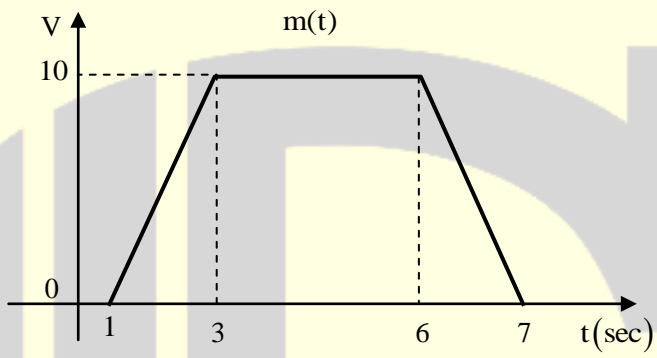

$S_{PM}(t)$ and $S_{FM}(t)$ as defined below, are the phase modulated and the frequency modulated waveforms, respectively, corresponding to the message signal m(t) shown in the figure.

$$S_{PM}(t) = \cos\left(1000\pi t + K_p m(t)\right)$$

$$\text{and } S_{FM}(t) = \cos\left(1000\pi t + K_f \int_{-\infty}^{t} m(\tau)d\tau\right)$$

Where K_p is the phase deviation constant in radians/volt and K_f is the frequency deviation constant in radians/second/volt. If the highest instantaneous frequencies of $S_{PM}(t)$ and $S_{FM}(t)$ are same, then the value of the ratio $\frac{K_p}{K_f}$ is _____ seconds.

Answer: (2)

© All rights reserved by Thinkcell Learning Solutions Pvt. Ltd. No part of this booklet may be reproduced or utilized in any form without the written permission.

51.

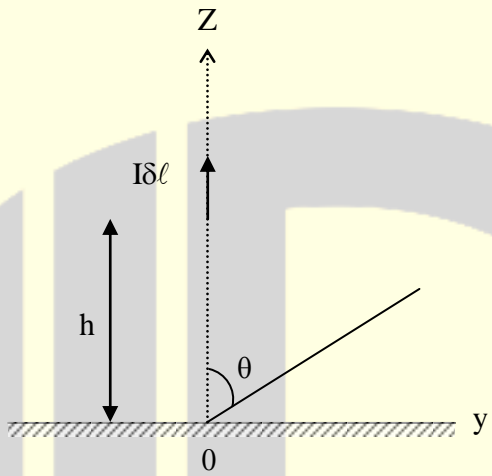

For an infinitesimally small dipole in free space, the electric field E_θ in the far field is proportional to $\left(e^{-jkr}/r\right)\sin\theta$, where $k = 2\pi/\lambda$. A vertical infinitesimally small electric dipole $(\delta\ell << \lambda)$ is placed at a distance h (h>0) above an infinite ideal conducting plane, as shown in the figure. The minimum value of h, for which one of the maxima in the far field radiation pattern occurs at $\theta = 60°$, is

(A) 0.5λ (B) λ (C) 0.25λ (D) 0.75λ

Answer: (B) Click here to watch video explanation

52. The transfer function of a stable discrete-time LTI system is $H(z) = \dfrac{K(z-\alpha)}{z+0.5}$ where K and α are real numbers. The value of α **(rounded off to one decimal place)** with $|\alpha| > 1$, for which the magnitude response of the system is constant over all frequencies, is _____.

Answer: (-2) Click here to watch video explanation

53. X is a random variable with uniform probability density function in the interval $[-2,10]$. For $Y = 2X - 6$, the conditional probability $P(Y \le 7 | X \ge 5)$ **(rounded off to three decimal places)** is _____.

Answer: (0.3)

© All rights reserved by Thinkcell Learning Solutions Pvt. Ltd. No part of this booklet may be reproduced or utilized in any form without the written permission.

54.

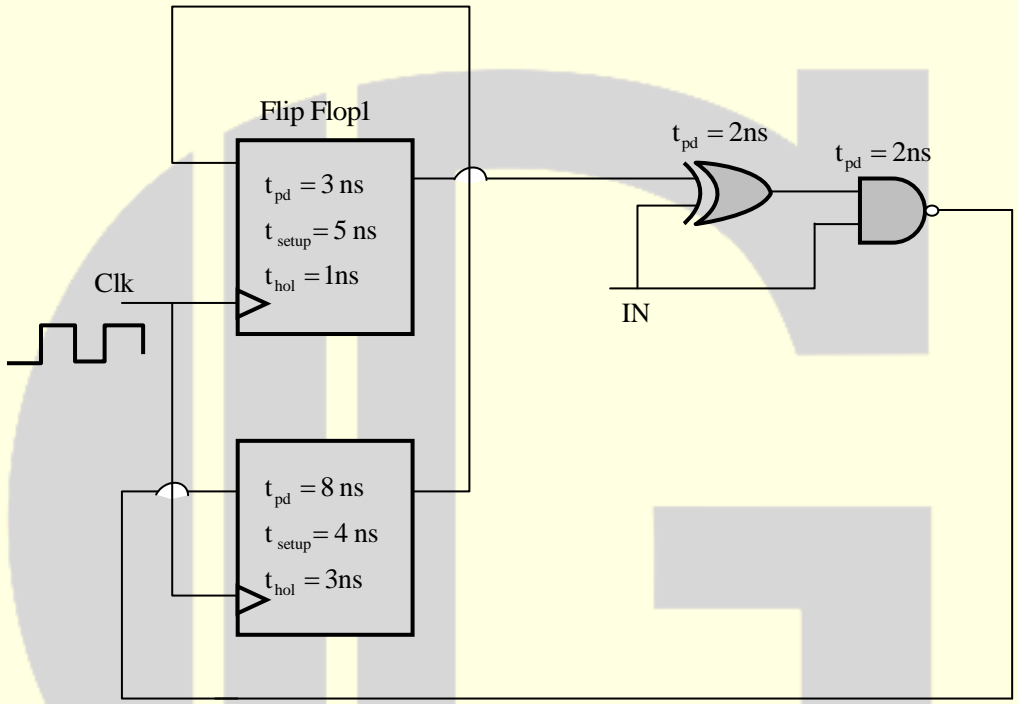

For the components in the sequential circuit shown below, t_{pd} is the propagation delay, t_{setup} is the setup time, and t_{hold} is the hold time. The maximum clock frequency **(rounded off to the nearest integer)**, at which the given circuit can operate reliably, is _____MHz.

Answer: (76.92)

© All rights reserved by Thinkcell Learning Solutions Pvt. Ltd. No part of this booklet may be reproduced or utilized in any form without the written permission.

55.

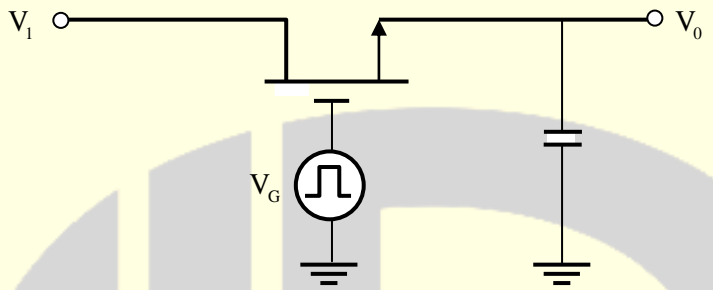

An enhancement MOSFET of threshold voltage 3 V is being used in the sample and hold circuit given below. Assume that the substrate of the MOS device is connected to -10V. If the input voltage V_I lies between $\pm 10V$, the minimum and the maximum values of V_G required for proper sampling and holding respectively, are

(A) 3V and -3V (B) 13V and -7V (C) 10V and -10V (D) 10 V and -13 V

Answer: (B)

© All rights reserved by Thinkcell Learning Solutions Pvt. Ltd. No part of this booklet may be reproduced or utilized in any form without the written permission.

Follow us @

@gateforum

@gateforumedu

@gateforumedu

For more details visit gateforumonline.com

© All rights reserved by Thinkcell Learning Solutions Pvt. Ltd. No part of this booklet may be reproduced or utilized in any form without the written permission.