GATEFORUM
Engineering Success

GATE PREVIOUS YEAR SOLVED PAPERS

Mechanical Engineering
Previous Year Solved Papers

GATEFORUM Pioneers in Digital courses for GATE since 2008 has long history of training students through innovative courses. Currently GATEFORUM offers a wide range of courses from eGATE, GATE Online, Gdrive to Online TarGATE. Since inception, we have trained more 3,00,000 students since inception.

For more details visit gateforumonline.com

© All rights reserved by Thinkcell Learning Solutions Pvt. Ltd. No part of this booklet may be reproduced or utilized in any form without the written permission.

GENERAL APTITUDE

Q. No. 1 - 5 Carry One Mark Each

1. Define [x] as the greatest integer less than or equal to x, for each $x \in (-\infty, \infty)$. If $y = [x]$, then area under y for $x \in [1,4]$ is _____.

(A) 6 (B) 3 (C) 4 (D) 1

Answer: (A)

2. He is known for his unscrupulous ways. He always sheds _____ tears to deceive people.

(A) crocodile (B) fox's (C) crocodile's (D) fox

Answer: (A)

3. Jofra Archer, the England fast bowler, is _____then accurate.

(A) more fast (B) more faster (C) less fast (D) faster

Answer: (A)

4. Select the word that fits the analogy:

Build: Building::Grow: _____.

(A) Growth (B) Grown (C) Grew (D) Growed

Answer: (A)

5. I do not think you know the case well enough to have opinions. Having said that, I agree with your other point.

What does the phrase "having said that" mean in the given text?

(A) as opposed to what I have said

© All rights reserved by Thinkcell Learning Solutions Pvt. Ltd. No part of this booklet may be reproduced or utilized in any form without the written permission.

(B) in addition to what I have said

(C) contrary to what I have said

(D) despite what I have said

Answer: (D)

Q. No. 6 - 10 Carry Two Marks Each

6. Crowd funding deals with mobilisation of funds for a project from a large number of people, who would be willing to invest smaller amounts through web-based platform in the project.

Based on the above paragraph, which of the following is correct about crowd funding?

(A) Funds raised through coerced contributions on web-based platforms.

(B) Funds raised through voluntary contributions on web-based platforms.

(C) Funds raised through large contributions on web-based platforms.

(D) Funds raised through unwilling contributions on web-based platforms.

Answer: (B)

7. P, Q, R and S are to be uniquely coded using α and β. If P is coded as $\alpha\alpha$ and Q as $\alpha\beta$, then R and S, respectively, can be coded as_____.

(A) $\alpha\beta$ and $\beta\beta$ (B) $\beta\beta$ and $\alpha\alpha$ (C) $\beta\alpha$ and $\beta\beta$ (D) $\beta\alpha$ and $\alpha\beta$

Answer: (C)

8. The sum of the first n terms in the sequence 8, 88, 888, 8888, … is _____.

(A) $\frac{80}{81}\left(10^n-1\right)+\frac{8}{9}n$ (B) $\frac{81}{80}\left(10^n-1\right)+\frac{9}{8}n$

(C) $\frac{81}{80}\left(10^n-1\right)-\frac{9}{8}n$ (D) $\frac{80}{81}\left(10^n-1\right)-\frac{8}{9}n$

Answer: (D)

© All rights reserved by Thinkcell Learning Solutions Pvt. Ltd. No part of this booklet may be reproduced or utilized in any form without the written permission.

9.

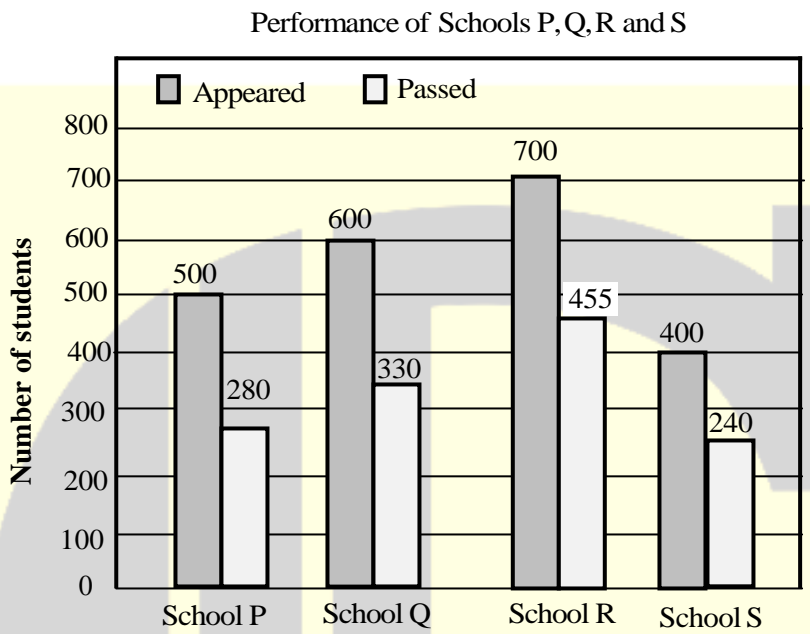

The bar graph shows the data of the students who appeared and passed in an examination for four schools P, Q, R and S. The average of success rates (in percentage) of these four schools is _____.

(A) 59.0% (B) 59.3% (C) 58.5% (D) 58.8%

Answer: (A)

10. Select the graph that schematically represents BOTH $y = x^m$ and $y = x^{1/m}$ properly in the interval $0 \le x \le 1$. for integer values of m, where $m > 1$.

(A)

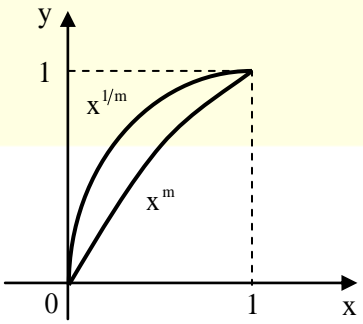

(B)

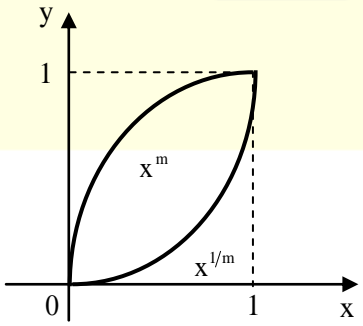

© All rights reserved by Thinkcell Learning Solutions Pvt. Ltd. No part of this booklet may be reproduced or utilized in any form without the written permission.

(C)

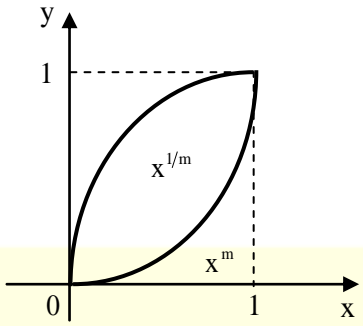

(D)

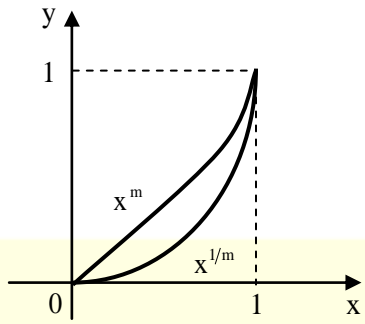

Answer: (C)

MECHANICAL ENGINEERING

Q. No. 1 to 25 Carry One Mark Each

1. A company is hiring to fill four managerial vacancies. The candidates are five men and three women. If every candidate is equally likely to be chosen then the probability that at least one woman will be selected is _____ (round off to 2 decimal places).

Answer: (0.93)

2. The Laplace transform of a function $f(t)$ is $L(f) = \frac{1}{(s^2+\omega^2)}$. Then, f(t) is

(A) $f(t) = \frac{1}{\omega^2}(1-\cos\omega t)$

(B) $f(t) = \frac{1}{\omega}\sin\omega t$

(C) $f(t) = \frac{1}{\omega}\cos\omega t$

(D) $f(t) = \frac{1}{\omega^2}(1-\sin\omega t)$

Answer: (B)

3.

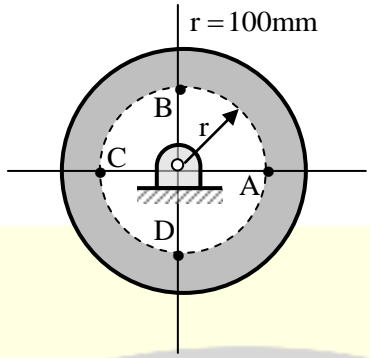

A balanced rigid disc mounted on a rigid rotor has four identical point masses, each of 10 grams, attached to four points on the 100 mm radius circle shown in the figure.

© All rights reserved by Thinkcell Learning Solutions Pvt. Ltd. No part of this booklet may be reproduced or utilized in any form without the written permission.

The rotor is driven by a motor at uniform angular speed of 10 rad/s. If one of the masses gets detached then the magnitude of the resultant unbalance force on the rotor is _____N (round off to 2 decimal places).

Answer: (0.1)

4. The stress state at a point in a material under plane stress condition is equi-biaxial tension with a magnitude of 10 MPa. If one unit on the $\sigma - \tau$ plane is 1 MPa, the Mohr's circle representation of the state-of-stress is given by

(A) a circle with radius equal to principal stress and its center at the origin of the $\sigma - \tau$ plane

(B) a circle with a radius of 10 units on the $\sigma - \tau$ plane

(C) a point on the τ axis is distance of 10 units from the origin

(D) a point on the σ axis at a distance of 10 units from the origin

Answer: (D)

5.

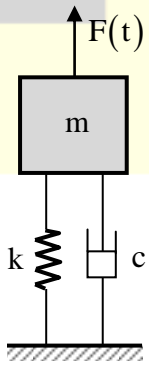

A single-degree-of-freedom oscillator is subjected to harmonic excitation $F(t) = F_0 \cos(\omega t)$ as shown in the figure.

© All rights reserved by Thinkcell Learning Solutions Pvt. Ltd. No part of this booklet may be reproduced or utilized in any form without the written permission.

The non-zero value of ω, for which the amplitude of the force transmitted to the ground will be F_0, is

(A) $\sqrt{\frac{k}{m}}$ (B) $\sqrt{\frac{k}{2m}}$ (C) $\sqrt{\frac{2k}{m}}$ (D) $2\sqrt{\frac{k}{m}}$

Answer: (C)

---

6. Multiplication of real valued square matrices of same dimension is

(A) commutative

(B) not always possible to compute

(C) always positive definite

(D) associative

Answer: (D)

---

7. The velocity field of an incompressible flow in a Cartesian system is represented by

$$\vec{V} = 2\left(x^2 - y^2\right)\hat{i} + v\hat{j} + 3\hat{k}$$

Which one of the following expressions for v is valid?

(A) –4xy –4xz (B) –4xz + 6xy (C) 4xz –6xy (D) 4xy + 4xz

Answer: (A)

---

8. A helical gear with 20° pressure angle and 30° helix angle mounted at the mid span of a shaft that is supported between two bearings at the ends. The nature of the stresses induced in the shaft is

(A) normal stress due to bending in two planes; shear stress due to torsion

(B) normal stress due to bending in two planes and axial loading; shear stress due to torsion

(C) normal stress due to bending only

(D) normal stress due to bending in one plane and axial loading; shear stress due to torsion

Answer: (B)

© All rights reserved by Thinkcell Learning Solutions Pvt. Ltd. No part of this booklet may be reproduced or utilized in any form without the written permission.

9. A flywheel is attached to an engine to keep its rotational speed between 100 rad/s and 110 rad/s. If the energy fluctuation in the flywheel between these two speeds is 1.05kJ then the moment of inertia of the flywheel is _____kg.m^2. (round off to 2 decimal places).

Answer: (1)

10.

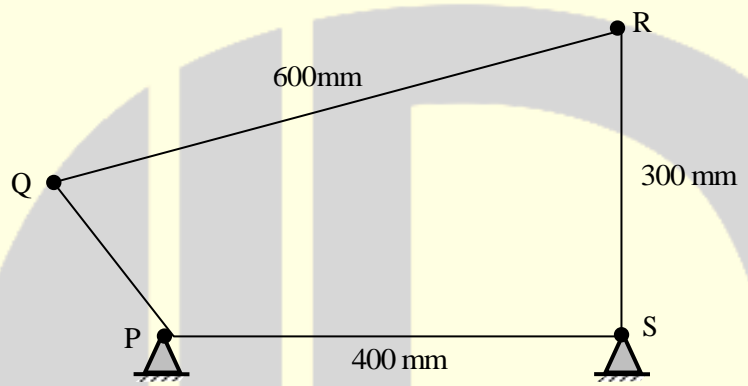

A four bar mechanism is shown below.

For the mechanism to be crank-rocker mechanism, the length of the link PQ can be

(A) 200 mm (B) 350 mm (C) 300 mm (D) 80 mm

Answer: (D)

11. For three vectors $\vec{A} = 2\hat{j} - 3\hat{k}, \vec{B} = -2\hat{i} + \hat{k}$ and $\vec{C} = 3\hat{i} - \hat{j}$, where $\hat{i}, \hat{j}$ and $\hat{k}$ are unit vectors along the axes of a right-handed rectangular/Cartesian coordinate system, the value of $\left(\vec{A}.\left(\vec{B} \times C\right) + 6\right)$ is _____.

Answer: (6)

12. For an ideal gas, a constant pressure line and a constant volume line intersect at a point, in the Temperature (T) versus specific entropy (s) diagram, C_p is the specific heat at constant pressure and C_v is

© All rights reserved by Thinkcell Learning Solutions Pvt. Ltd. No part of this booklet may be reproduced or utilized in any form without the written permission.

the specific heat at constant volume. The ratio of the slopes of the constant pressure and constant volume lines at the point of intersection is

(A) $\frac{C_V}{C_P}$ (B) $\frac{C_P - C_V}{C_P}$ (C) $\frac{C_P}{C_V}$ (D) $\frac{C_P - C_V}{C_V}$

Answer: (A)

13. The value of $\lim_{x \to 1}\left(\frac{1-e^{-c(1-x)}}{1-xe^{-c(1-x)}}\right)$ is

(A) $\frac{c+1}{c}$ (B) $c+1$ (C) $\frac{c}{c+1}$ (D) c

Answer: (C)

14. In a concentric tube counter-flow heat exchanger, hot oil enters at 102°C and leaves at 65°C. Cold water enters at 25°C and leaves at 42°C. The log mean temperature difference (LMTD) is _____°C (round off to one decimal place).

Answer: (49.33)

15. A sheet metal with a stock hardness of 250 HRC has to be sheared using a punch and a die having a clearance of 1 mm between them. If the stock hardness of the sheet metal increases to 400 HRC, the clearance between the punch and the die should be _____ mm.

Answer: (1.265)

16. Which of the following function f(z), of the complex variable z, is NOT analytic at all the point of the complex plane?

(A) $f(z) = z^2$ (B) $f(z) = \sin z$ (C) $f(z) = \log z$ (D) $f(z) = e^x$

Answer: (C)

© All rights reserved by Thinkcell Learning Solutions Pvt. Ltd. No part of this booklet may be reproduced or utilized in any form without the written permission.

17. The base of a brass bracket needs rough grinding. For this purpose, the most suitable grinding wheel grade specification is

(A) A50G8V (B) A30D12V (C) C30Q12V (D) C90J4B

Answer: (C)

18. Match the following.

Heat treatment process	Effect
P. Tempering	1. Strengthening
Q. Quenching	2. Toughening
R. Annealing	3. Hardening
S. Normalizing	4. Softening

(A) P-4, Q-3, R-2, S-1 (B) P-1, Q-1, R-3, S-2

(C) P-3, Q-3, R-1, S-3 (D) P-2, Q-3, R-4, S-1

Answer: (D)

19. The compressor of a gas turbine plant, operating on an ideal intercooled Brayton cycle, accomplishes an overall compression ratio of 6 in a two-stage compression process. Intercooling is used to cool the air coming out from the first state to the inlet temperature of the first stage, before its entry to the second stage. Air enters the compressor at 300K and 100 kPa. If the properties of gas are constant, the intercooling pressure for minimum compressor work is _____kPa (round off to 2 decimal places).

Answer: (244.95)

20.

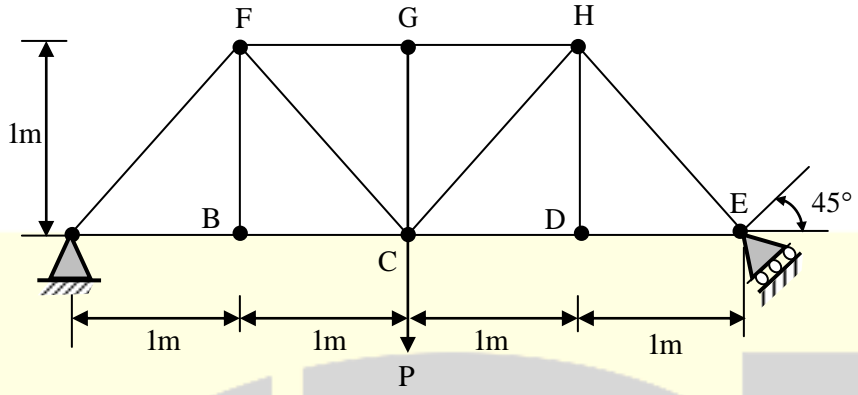

The members carrying zero force (i.e. zero-force members) in the truss shown in the figure, for any load P > 0 with no appreciable deformation of the truss (i.e. with no appreciable change in angles between the members), are

© All rights reserved by Thinkcell Learning Solutions Pvt. Ltd. No part of this booklet may be reproduced or utilized in any form without the written permission.

(A) BF, DH, GC, CD and DE only
(B) BF, DH and GC only
(C) BF, DH, GC, FG and GH only
(D) BF and DH only

Answer: (A)

21. For an ideal gas, the value of the Joule-Thomson coefficient is

(A) zero
(B) negative
(C) positive
(D) indeterminate

Answer: (A)

22. Match the following non-dimensional numbers with the corresponding definitions:

Non-dimensional number	Definition
P. Reynolds number	**1.** $\frac{\text{Byoyancy force}}{\text{Viscous force}}$
Q. Grashof number	**2.** $\frac{\text{Momentum diffusivity}}{\text{Thermal diffusivity}}$
R. Nusselt number	**3.** $\frac{\text{Inertia force}}{\text{Viscous force}}$
S. Prandtl number	**4.** $\frac{\text{Convective heat transfer}}{\text{Conduction heat transfer}}$

(A) P-1, Q-3, R-2, S-4
(B) P-4, Q-3, R-1, S-2
(C) P-3, Q-1, R-4, S-2
(D) P-3, Q-1, R-2, S-4

Answer: (C)

© All rights reserved by Thinkcell Learning Solutions Pvt. Ltd. No part of this booklet may be reproduced or utilized in any form without the written permission.

GATEFORUM Engineering Success

GATE REFRESHER COURSE

Mechanical Engineering

GATEFORUM Pioneers in Digital courses for GATE since 2008 offers **GATE refresher course** giving you access to video solutions for previous 11 years GATE questions and Topic-wise formula Compendium (Handbook).

Enroll now and get 20% discount use Promo Code GATEPAPERS

For more details visit gateforumonline.com

© All rights reserved by Thinkcell Learning Solutions Pvt. Ltd. No part of this booklet may be reproduced or utilized in any form without the written permission.

23. The crystal structure of γ iron (austenite phase) is

(A) BCC (B) BCT (C) FCC (D) HCP

Answer: (C)

24. Froude number is the ratio of

(A) inertia forces to gravity forces (B) buoyancy forces to inertia forces

(C) buoyancy forces to viscous forces (D) inertia forces to viscous force

Answer: (A)

25. In the Critical Path Method (CPM), the cost-time slope of an activity is given by

(A) $\dfrac{\text{Normal Cost}}{\text{Crash Time} - \text{Normal Time}}$ (B) $\dfrac{\text{Crash Cost} - \text{Normal Cost}}{\text{Normal Time} - \text{Crash Time}}$

(C) $\dfrac{\text{Crash Cost} - \text{Normal Cost}}{\text{Crash Time}}$ (D) $\dfrac{\text{Crash Cost}}{\text{Crash Time} - \text{Normal Time}}$.

Answer: (B)

Q. No. 26 to 55 Carry Two Marks Each

26.

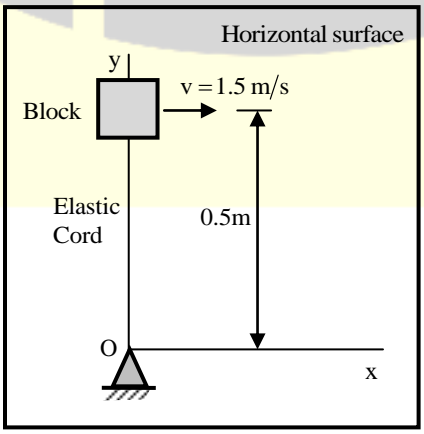

The 2 kg block shown in figure (top view) rests on a smooth horizontal surface and is attached to a massless elastic cord that has a stiffness 5 N/m.

© All rights reserved by Thinkcell Learning Solutions Pvt. Ltd. No part of this booklet may be reproduced or utilized in any form without the written permission.

The cord hinged at O is initially unstretched and always remains elastic. The block is given a velocity v of 1.5 m/s perpendicular to the cord. The magnitude of velocity in m/s of the block at the instant the cord is stretched by 0.4 m is

(A) 1.36 (B) 0.83 (C) 1.07 (D) 1.50

Answer: (A)

27. Consider two cases as below.

Case 1: A company buys 1000 pieces per year of a certain part from vendor 'X'. the changeover time is 2 hours and the piece is Rs. 10 per piece. The holding cost rate per part is 10% per year.

Case 2: For the same part, another vendor 'Y' offers a design where the changeover time is 6 minutes, with a price of Rs. 5 per piece, and a holding cost rate per part of 100% per year. The order size is 800 pieces per year from 'X' and 200 pieces per year from 'Y'.

Assume the cost of downtime as Rs. 200 per hour. The percentage reduction in the annual cost for Case 2, as compared to Case 1 is _____ (round off to 2 decimal places).

Answer: (8.2)

28. A steel part with surface area of 125 cm^2 is to be chrome coated through an electroplating process using chromium acid sulphate as an electrolyte. An increasing current is applied to the part according to the following current time relation.

$$I = 12 + 0.2t$$

Where, I = current (A) and t = time (minutes). The part is submerged in the plating solution for a duration of 20 minutes for plating purpose. Assuming the cathode efficiency of chromium to be 15% and the plating constant of chromium acid sulphate to be $2.50 \times 10^{-2}\ mm^3/A.s$, the resulting coating thickness on part surface is _____ μm (round off to one decimal place).

Answer: (0)

© All rights reserved by Thinkcell Learning Solutions Pvt. Ltd. No part of this booklet may be reproduced or utilized in any form without the written permission.

29. One kg of air, initially at a temperature at 127°C, expands reversibly at a constant pressure until the volume is doubled. If the gas constant of air is 287 J/kg.K, the magnitude of work transfer is _____kJ (round off to 2 decimal places).

Answer: (114.8)

30. Air (ideal gas) enters a perfectly insulated compressor at a temperature of 310K. The pressure ratio of the compressor is 6. Specific heat at constant pressure for air is 1005 J/kg.K and ratio of specific heats at constant pressure and constant volume is 1.4. Assume that specific heats of air are constant. If the isentropic efficiency of the compressor is 85 percent, the difference in enthalpies of air between the exit and the inlet of the compressor is _____ kJ/kg (round off to nearest integer).

Answer: (245.04)

31.

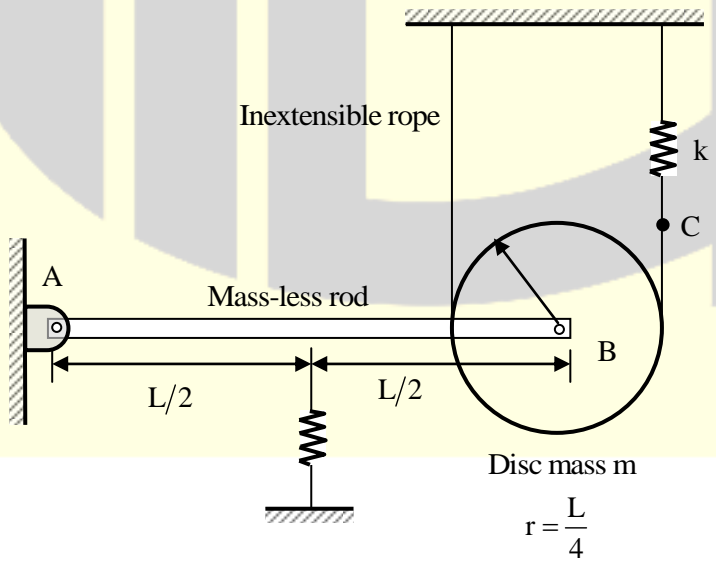

A rigid mass-less rod of length L is connected to a disc (pulley) of mass m and radius r = L/4 through a friction-less revolute joint. The other end of that rod is attached to a wall through a friction-less hinge. A spring of stiffness 2k is attached to the rod at its mid-span. An inextensible rope passes over half the disc periphery and is securely tied to a spring of stiffness k at point C as shown in the figure.

There is no slip between the rope and the pulley. The system is in static equilibrium in the configuration shown in the figure and the rope is always taut.

© All rights reserved by Thinkcell Learning Solutions Pvt. Ltd. No part of this booklet may be reproduced or utilized in any form without the written permission.

Neglecting the influence of gravity, the natural frequency of the system for small amplitude vibration is

(A) $\frac{3}{\sqrt{2}}\sqrt{\frac{k}{m}}$ (B) $\sqrt{\frac{3}{2}}\sqrt{\frac{k}{m}}$ (C) $\sqrt{\frac{k}{m}}$ (D) $\sqrt{3}\sqrt{\frac{k}{m}}$

Answer: (D)

32.

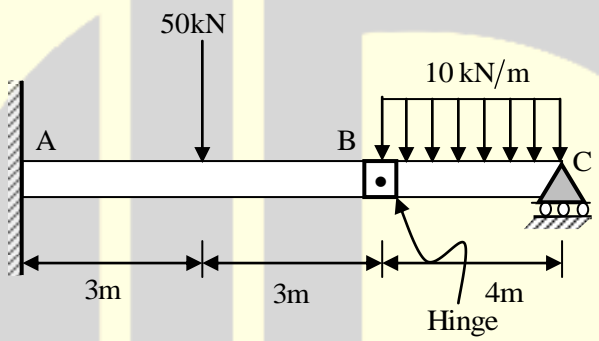

The magnitude of reaction force at joint C of the hinge-beam shown in the figure is _____ kN (round off to 2 decimal places).

Answer: (20)

33. For an assembly line, the production rate was 4 pieces per hour and the average processing time was 60 minutes. The WIP inventory was calculated. Now, the production rate is kept the same, and the average processing time is brought down by 30 percent. As a result of this change in the processing time, the WIP inventory.

(A) decreases by 25% (B) increases by 30%

(C) increases by 25% (D) decreases by 30%

Answer: (D)

34. Consider two exponentially distributed random variables X and Y, both having a mean of 0.50. Let Z = X + Y and r be the correlation coefficient between X and Y. If the variance of Z equals 0, then the value of r is _____ (round off to 2 decimal places).

Answer: (–1)

© All rights reserved by Thinkcell Learning Solutions Pvt. Ltd. No part of this booklet may be reproduced or utilized in any form without the written permission.

35.

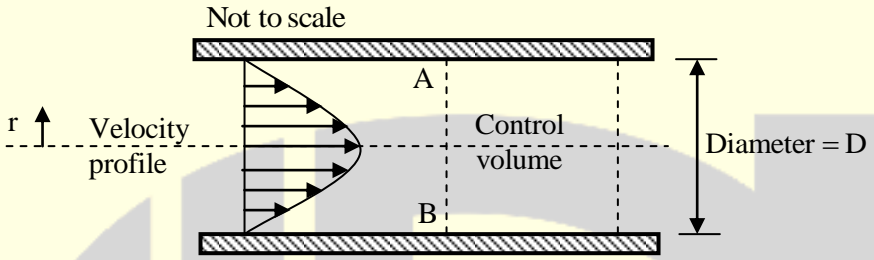

Consider steady, viscous, fully developed flow of a fluid through a circular pipe of internal diameter D. We know that the velocity profile forms a paraboloid about the pipe centre line, given by: $V = -C\left(r^2 - \frac{D^2}{4}\right)$ m/s, where C is a constant.

The rate of kinetic energy (in J/s) at the control surface A-B, as shown in the figure, is proportional to D^n. The value of n is _____ .

Answer: (8)

36.

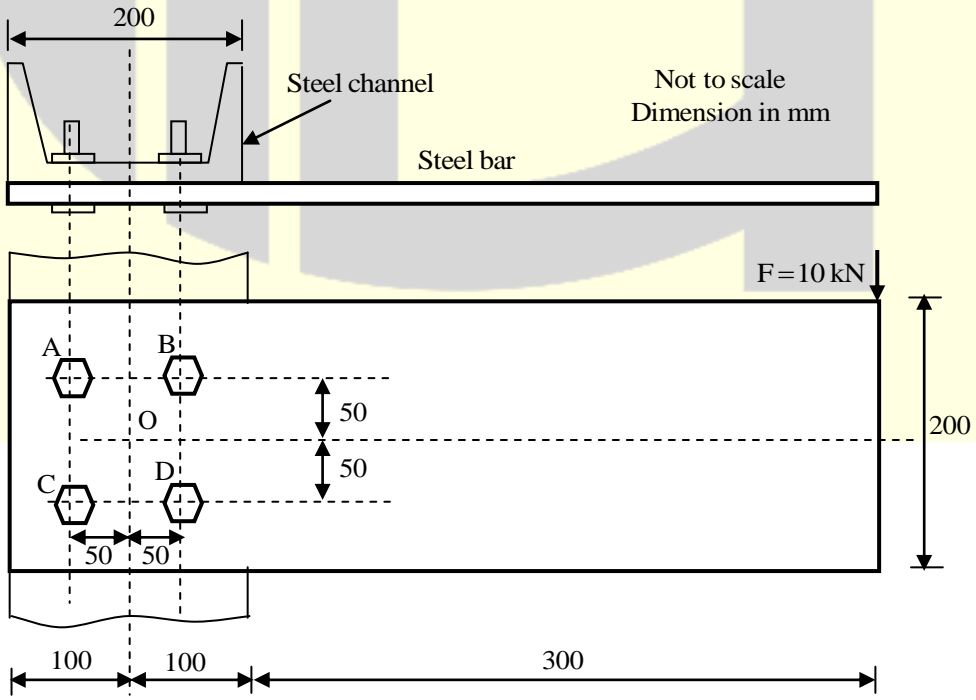

A rectangular steel bar of length 500 mm, width 100 mm, and thickness 15 mm is cantilevered to a 200 mm steel channel using 4 bolts, as shown.

© All rights reserved by Thinkcell Learning Solutions Pvt. Ltd. No part of this booklet may be reproduced or utilized in any form without the written permission.

For an external load of 10 kN applied at the tip of steel bar, the resultant shear load on the bolt at B, is _____ kN (round off to one decimal place).

Answer: (16)

37. In a turning process using orthogonal tool geometry, a chip length of 100 mm is obtained for an uncut chip length of 250 mm.

The cutting conditions are: cutting speed = 30 m/min, rake angle = 20°.

The shear plane angle is _____ degrees (round off to one decimal place).

Answer: (23.53)

38. The thickness of a steel plate with material strength coefficient of 210 MPa, has to be reduced from 20 mm to 15 mm in a single pass in a two-high rolling mill with a roll radius of 450 mm and rolling velocity of 28 m/min. If the plate has a width of 200 mm and its strain hardening exponent, n is 0.25, the rolling force required for the operation is _____kN (round off to 2 decimal places).

Note: Average Flow Stress = Material Strength Coefficient $\times \frac{(\text{True Strain})^n}{(1+n)}$

Answer: (1167.16)

39.

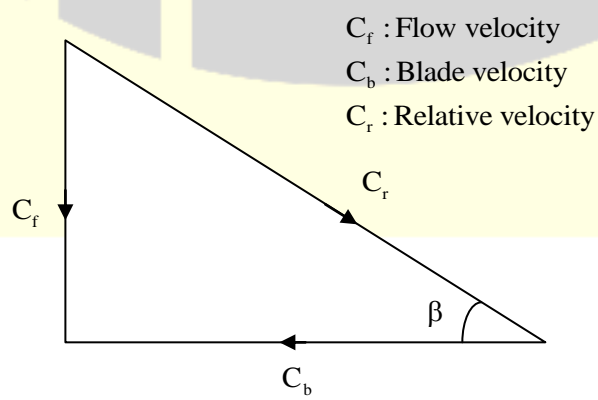

For a Kaplan (axial flow) turbine, the outlet blade velocity diagram at a section is shown in figure.

© All rights reserved by Thinkcell Learning Solutions Pvt. Ltd. No part of this booklet may be reproduced or utilized in any form without the written permission.

The diameter at this section is 3m. The hub and tip diameters of the blade are 2m and 4m, respectively. The water volume flow rate is 100 m^3/s. The rotational speed of the turbine is 300 rpm. The blade outlet angle β is _____ degrees (round off to one decimal place).

Answer: (12.68)

40. Two business owners Shveta and Ashoka run their business in two different states. Each of them, independent of the other, produces two products A and B, sells them at Rs 2,000 per kg and Rs. 3, 000 per kg, respectively, and uses Linear Programming to determine the optimal quantity of A and B to maximize their respective daily revenue. Their constrains are as follows:

(i) for each business owner, the production process is such that the daily production of A has to be at least as much as B, and the upper limit for production of B is 10 kg per day, and

(ii) the respective state regulations restrict Sheveta's production of A to less than 20 kg per day, and Ashoka's production of A to less than 15 kg per day. The demand of both A and B both the states is very high and everything produced is sold.

The absolute value of the difference in daily (optimal) revenue of Shveta and Ashok is _____ thousand Rupees (round off to 2 decimal places).

Answer: (10)

41. An analytic function of a complex variable $z = x + iy\left(i = \sqrt{-1}\right)$ is defined as

$$f(z) = x^2 - y^2 + i\psi(x, y),$$

where $\psi(x, y)$ is a real function. The value of the imaginary part of f(z) at $z = (1 + i)$ is _____round off to 2 decimal places).

Answer: (2.00)

42. A slot of 25 mm × 25 mm is to be milled in a workpiece of 300 mm length using a side and face milling cutter of diameter 100mm, width 25 mm and having 20 teeth.

© All rights reserved by Thinkcell Learning Solutions Pvt. Ltd. No part of this booklet may be reproduced or utilized in any form without the written permission.

For a depth of cut 5 mm, feed per tooth 0.1 mm, cutting speed 35 m/min and approach and over travel distance of 5 mm each, the time required for milling the slot is _____ minutes (round off to one decimal place).

Answer: (8.075)

43.

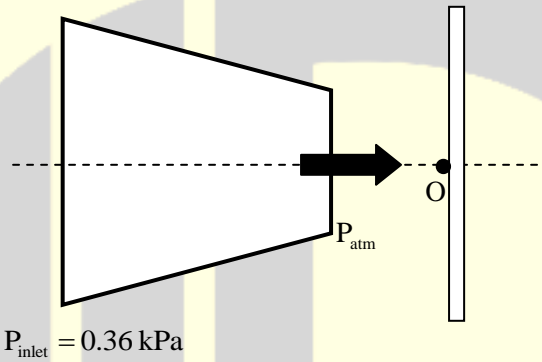

Air discharges steadily through a horizontal nozzle and impinges on a stationary vertical plate as shown in figure.

The inlet and outlet area of the nozzle are 0.1 m^2 and 0.02 m^2, respectively. Take air density as constant and equal to 1.2 kg/m^3. If the inlet gauge pressure of air is 0.36 kPa, the gauge pressure at point O on the plate is _____kPa (round off to two decimal places).

Answer: (0.375)

44. A strip of thickness 40 mm is to be rolled to a thickness of 20 mm using a two-high mill having rolls of diameter 200 mm. Coefficient of friction and arc length in mm, respectively are

(A) 0.39 and 44.72 (B) 0.45 and 38.84 (C) 0.45 and 44.72 (D) 0.39 and 38.84

Answer: (C)

© All rights reserved by Thinkcell Learning Solutions Pvt. Ltd. No part of this booklet may be reproduced or utilized in any form without the written permission.

45. A cam with translating flat-face follower is desired to have the follower motion

$$y(\theta) = 4\left[2\pi\theta - \theta^2\right], \qquad 0 \le \theta \le 2\pi.$$

Contact stress considerations dictate that the radius of curvature of the cam profile should not be less than 40 mm anywhere. The minimum permissible base circle radius is _____ mm (round off to one decimal place).

Answer: (48)

46. The evaluation of the definite integral $\int_{-1}^{1.4} x|x|dx$ by using Simpson's 1/3rd (one-third) rule with step size h = 0.6 yields

(A) 0.581 (B) 0.592 (C) 1.248 (D) 0.914

Answer: (B)

47. The indicated power developed by an engine with compression ratio of 8, is calculated using an air-standard Otto cycle (constant properties). The rate of heat addition is 10 kW. The ratio of specific heats at constant pressure and constant volume is 1.4. The mechanical efficiency of the engine is 80 percent.

The brake power output of the engine is _____kW (round off to one decimal place).

Answer: (4.5176)

48. A vector field is defined as

$$\vec{f}(x,y,z) = \frac{x}{\left[x^2+y^2+z^2\right]^{\frac{3}{2}}}\hat{i} + \frac{y}{\left[x^2+y^2+z^2\right]}\hat{j} + \frac{z}{\left[x^2+y^2+z^2\right]^{\frac{3}{2}}}\hat{k}$$

Where $\hat{i}, \hat{j}, \hat{k}$ are unit vectors along the axes of a right-handed rectangular/Cartesian coordinate system. The surface integral $\iint \vec{f}.d\vec{S}$ (where $d\vec{S}$ is an element surface area vector) evaluated over the inner and outer surfaces of a spherical shell formed by two concentric spheres with origin as the center, and internal and external radii of 1 and 2, respectively, is

© All rights reserved by Thinkcell Learning Solutions Pvt. Ltd. No part of this booklet may be reproduced or utilized in any form without the written permission.

(A) 4π (B) 0 (C) 2π (D) 8π

Answer: (B)

49. The following data applies to basic shaft system:

tolerance for hole = 0.002 mm,

tolerance for shaft = 0.01 mm,

allowance = 0.003 mm,

basis size = 50 mm

The maximum hole size is _____ mm (round off two 3 decimal places).

Answer: (50.005)

50. In a disc-type axial clutch, the friction contact takes places within an annular region with outer and inner diameters 250 mm and 50 mm, respectively. An axial force F_1 is needed to transmit a torque by a new clutch. However, to transmit the same torque, one needs an axial force F_2 when the clutch wears out. If contact pressure remains uniform during operation of a new clutch while the wear is assumed to be uniform for an old clutch, and the coefficient of friction does not change, then the ratio F_1/F_2 is _____ (round off to 2 decimal places).

Answer: (0.88)

51.

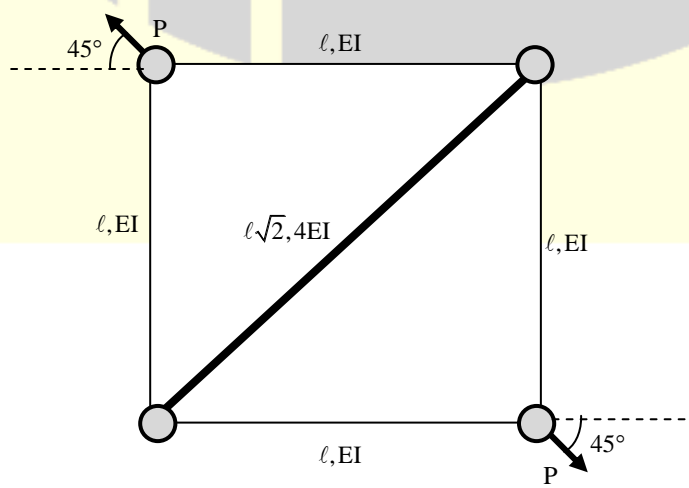

© All rights reserved by Thinkcell Learning Solutions Pvt. Ltd. No part of this booklet may be reproduced or utilized in any form without the written permission.

The truss shown in the figure has four members of length ℓ and flexural rigidity EI, and one member of length $\ell\sqrt{2}$ and flexural rigidity 4EI. The truss is loaded by a pair of forces of magnitude P, as shown in figure above.

The smallest value of P, at which any of the truss members will buckle is

(A) $\frac{\sqrt{2}\pi^2 EI}{\ell^2}$ (B) $\frac{\pi^2 EI}{\ell^2}$ (C) $\frac{2\pi^2 EI}{\ell^2}$ (D) $\frac{\pi^2 EI}{2\ell^2}$

Answer: (C)

52.

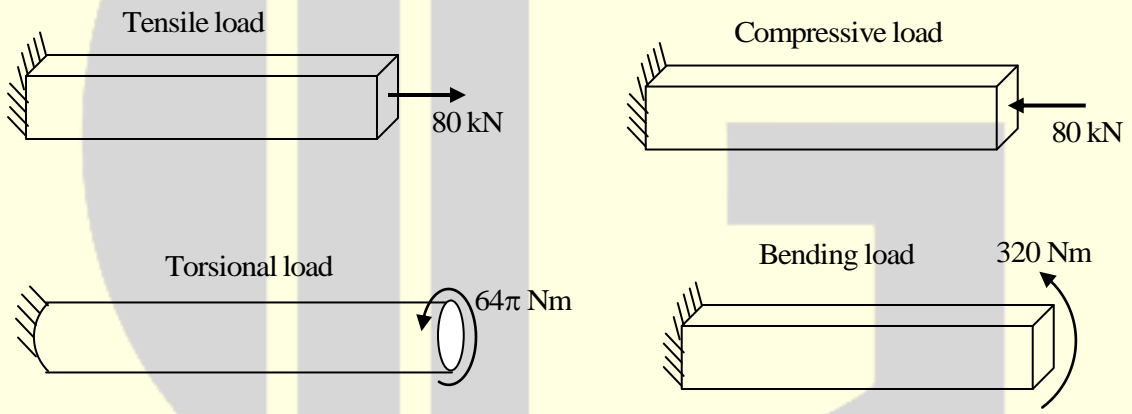

Bars of square and circular cross-section with 0.5m length are made of a material with shear strength of 20 MPa. The square bar cross-section dimension is 4cm × 4cm and the cylindrical bar cross-section diameter is 4cm. The specimens are loaded as shown in the figure.

Which specimens(s) will fail due to the applied load as per maximum shear stress theory?

(A) Tensile and compressive load specimens (B) Torsional load specimen

(C) None of the specimens (D) Bending load specimen

Answer: (A)

53.

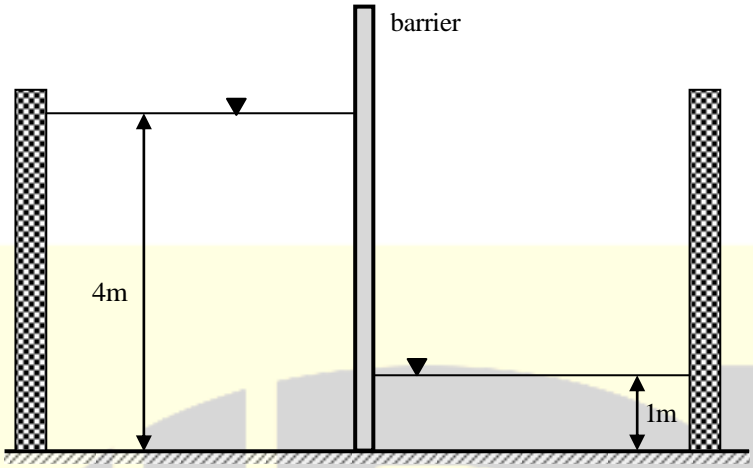

The barrier shown between two water tanks of unit width (1m) into the plane of the screen is modeled as a cantilever.

© All rights reserved by Thinkcell Learning Solutions Pvt. Ltd. No part of this booklet may be reproduced or utilized in any form without the written permission.

Taking the density of water as 1000 kg/m^3, and the acceleration due to gravity as 10 m/s^2, the maximum absolute bending moment developed in the cantilever is _____kN-m (round off to the nearest integer).

Answer: (105)

---

54. A small metal bead (radius 0.5 mm), initially at 100°C, when placed in a stream of fluid at 20°C, attains a temperature of 28°C in 4.35 seconds. The density and specific heat of the metal are 8500 kg/m^3 and 400 J/kg.K, respectively. If the bead is considered as lumped system, the convective heat transfer coefficient (in W/m^2.K) between the metal bead and the fluid stream is

(A) 283.3 (B) 449.7 (C) 149.9 (D) 299.8

Answer: (D)

---

55. For an ideal Rankine cycle operating between pressure of 30 bar and 0.04 bar, the work output from the turbine is 903 kJ/kg and the work input to the feed pump is 3 kJ/kg. The specific steam consumption is _____kg/kW.h (round off to 2 decimal places).

Answer: (4)

© All rights reserved by Thinkcell Learning Solutions Pvt. Ltd. No part of this booklet may be reproduced or utilized in any form without the written permission.

Follow us @

@gateforum

@gateforumedu

@gateforumedu

For more details visit gateforumonline.com

© All rights reserved by Thinkcell Learning Solutions Pvt. Ltd. No part of this booklet may be reproduced or utilized in any form without the written permission.