ELECTRICAL ENGINEERING

PAPER-II

Time Allowed: **Three Hours** Maximum Marks: **300**

Question Paper Specific Instructions

Please reach each of the following instruction carefully before attempting questions:

*There are **EIGHT** questions divided in **TWO** sections.*

*Candidate has to attempt **FIVE** questions in all*

*Questions **No.1** and **5** are **compulsory** and out of the remaining, any **THREE** are to be attempted choosing at least **ONE** question from each section.*

The number of marks carried by a question/part is indicated against it.

Attempts of questions shall be counted in sequential order. Unless struck off, attempt of a question shall be counted even if attempted partly.

Any page of portion of the page left blank in the Question-cum-Answer Booklet must be clearly struck off.

Assume suitable data, if considered necessary and indicate the same clearly.

Unless otherwise mentioned, symbols and rotations carry their usual standard meanings.

*Answers must be written in **ENGLISH** only.*

SECTION-A

1. **(a)** A 10 kW, 400 V, 50 Hz, 4-pole delta-connected squirrel-cage induction motor is excited by 90V with blocked rotor. The machine consumes 1350 watts and draws 35 A from a.c. mains. The d.c. resistance of stator winding per phase is 0.6Ω. Assuming effective a.c. resistance per phase to be 1.2 times the d.c. value, compute the starting torque for direct on line starting. Assume $x_2 << X_m$.

[12 Marks]

(b) The per phase parameters of 50 Hz, 100 km long, 3-phase transmission line are $R = 10\Omega$, L = 111.7 mH, $C = 0.9954\ \mu F$. The transmission line delivers 20 MW at a power factor of 0.8 lagging and 66kV to a balanced load. Calculate the sending end voltage, efficiency and regulation using nominal-T representation.

[12 Marks]

(c) Determine the ripple factor, form factor and utilization factor for a single-phase diode bridge rectifier supplying a purely resistive load.

[12 Marks]

(d) The unit step response of a unity feedback system is $C(t) = 1 + e^{-4t} - 2e^{-2t}$.

Determine

(i) the type and order of the system;

(ii) the static error constants of the system;

(iii) the open-loop poles of the system.

[12 Marks]

© All rights reserved by Thinkcell Learning Solutions Pvt. Ltd. No part of this booklet may be reproduced or utilized in any form without the written permission.

(e)

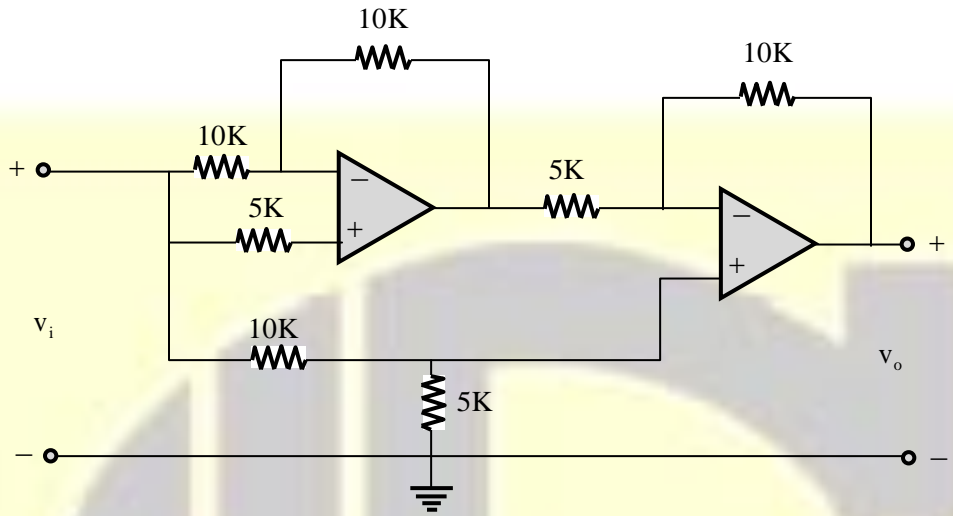

Find the gain v_o/v_i for the ideal OP-AMP shown in the figure below:

[12 Marks]

2. **(a)** A single-phase transformer, having 1000 and 800 number of turns (weighing 80 kg of copper) in primary and secondary windings, is wound over hot-rolled steel core $(\mu_r = 6000)$ of uniform cross-sectional area of 80 cm^2 weighing 100 kg. What will be the maximum primary voltage at 50 Hz that can be applied to primary winding which does not force the flux in core to exceed 1.2T? What is the corresponding exciting current?

If the core of this transformer is replaced by CRGO with maximum flux density capability of 1.6T, find the saving in core and wire material assuming volume density of both core materials to be approximately same and they have same core flux. Assume mean magnetic path length of 160 cm and $\mu_0 = 4\pi \times 10^{-7}$.

[20 Marks]

(b) The open-loop transfer function of a unity feedback system is given as

$$G(s)H(s) = \frac{4s + a}{s(s^2 + 4s + 9)}$$

Draw the root locus of the system when a varies from 0 to $+\infty$.

[20 Marks]

© All rights reserved by Thinkcell Learning Solutions Pvt. Ltd. No part of this booklet may be reproduced or utilized in any form without the written permission.

(c) A set of 10 readings whose individual values are less than $(127)_{10}$ is stored in memory location starting at XX80H. Write an assembly language program-

(i) to check each reading to determine whether it is +ve or –ve;

(ii) to reject all negative readings;

(iii) to add all +vereadings;

(iv) to output this sum to PORT 1, at any time when the sum exceeds eight bits to indicate overflow, otherwise display the sum to PORT 2.

[20 Marks]

---

3. **(a)** The self and mutual inductances of two coupled coils of an electromagnetic relay are given by

$$L_1 = \frac{2}{x}, L_2 = \frac{3}{x} \text{ and } M = \frac{4}{x}$$

Over a certain displacement x in meters. Obtain the expression for force on armature as a function of time, if $i_1 = I_{m_1} \sin \omega_1 t$ and $i_2 = I_{m_2} \sin \omega_2 t$. Find the magnitude of average force in case

(i) $\omega_1 \neq \omega_2$ and

(ii) $\omega_1 = \omega_2$.

[20 Marks]

(b)

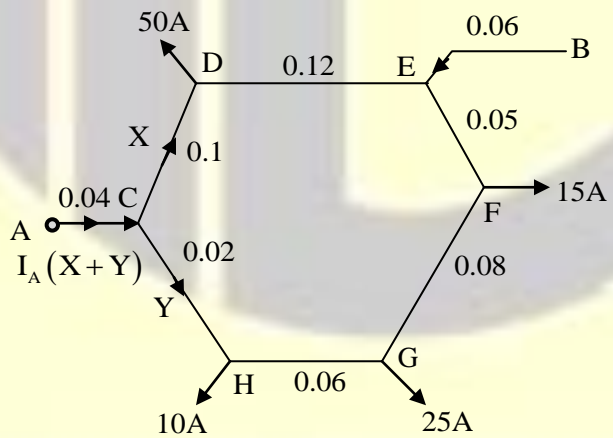

Determine the currents supplied to ring mains shown in the figure below from A to B, when $V_A = V_B$ and $V_B = V_A + 6$ volts:

[20 Marks]

© All rights reserved by Thinkcell Learning Solutions Pvt. Ltd. No part of this booklet may be reproduced or utilized in any form without the written permission.

(c) A three-phase, three-pulse, half-wave controlled rectifier is supplying an R-L load, where $L \to \infty$. A freewheeling diode is also connected across this load. Determine the fundamental displacement factor and distortion factor for this converter as a function of firing angle α and hence determine the power factor of the converter.

[20 Marks]

---

4. **(a)** A shunt motor is connected to a constant d.c. voltage source and it drives a constant load torque. Determine the effect of back e.m.f E_a on speed as a function of flux, when $E_a < V_{t/2}$ and $E_a > V_{t/2}$.

[20 Marks]

(b) A d.c. link has a loop resistance of 40 Ω and is connected to transformers giving secondary voltage of 120 kV at each end. The bridge-connected converters operate as follows:

Rectifier: $\alpha = 15°, X = 15\Omega$

Inverter: $\beta = 25°, X = 15\Omega$

Calculate the direct current delivered, if the inverter operates on constant ignition angle β control.

[20 Marks]

(c)

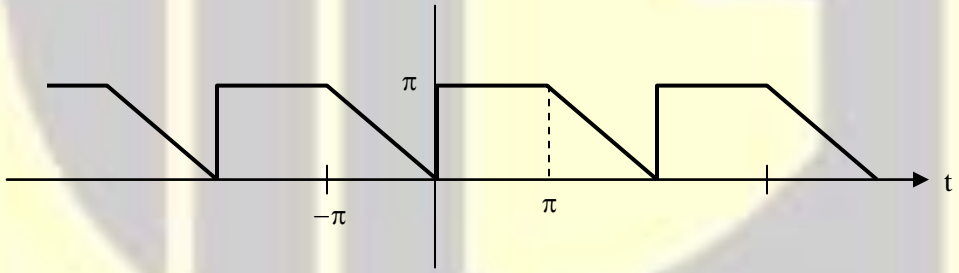

Write down the trigonometric Fourier series representation of the following signal:

[20 Marks]

© All rights reserved by Thinkcell Learning Solutions Pvt. Ltd. No part of this booklet may be reproduced or utilized in any form without the written permission.

SECTION-B

5. **(a)** An 11000/440V, 50 Hz, 800 kVA transformer draws 7.5 kW when excited at normal voltage and frequency with secondary circuit open. At reduced voltage with full-load current, the transformer requires 1.42 kW input, when the secondary is short-circuited. Calculate the all-day efficiency, if the duty cycle of the transformer is as follows:

500 kW	0.8 p.f.	6 hours
700 kW	0.9 p.f	4 hours
300 kW	0.95 p.f.	3 hours
No load	–	11 hours

[12 Marks]

(b) A single-phase a.c. voltage regulator is made of anti-parallel combination of a thyristor and a diode. This controller is connected to a resistive load of 2Ω from a 220V, 50Hz supply. Determine the average and r.m.s values of thyristor and diode currents for $\alpha = 60°$.

[12 Marks]

(c) Find the phase margin and gain margin of a feedback system with

$$G(s)H(s) = \frac{e^{-0.1s}}{s}$$

Is the feedback system stable?

[12 Marks]

(d) Convert a D flip-flop into a J-K flip flop. Use additional logic gates. Draw the implementation.

[12 Marks]

(e) Determine the Laplace transform and the ROC of the signal.

$$x(t) = e^{at}u(t-k)$$

[12 Marks]

© All rights reserved by Thinkcell Learning Solutions Pvt. Ltd. No part of this booklet may be reproduced or utilized in any form without the written permission.

6. **(a)** Develop an expression for torque of a 3-phase induction motor from first principles and show that

$$\frac{T_{dm}}{T_{f\ell}} = \frac{1}{2}\frac{\beta^2 + S_{f\ell}^2}{\beta S_{f\ell}}$$

Where $\beta = \frac{R_2}{X_2}$, T_{dm} and T_{f1} are breakdown and full-load torque respectively, S_{f1} is the value of slip at full-load torque.

[20 Marks]

(b) An angle-modulated signal has a carrier

$$V_c = 6\cos(2\pi 110\,\text{MHz}\,t)$$

That produces a frequency deviation of 75 kHz due to information signal and a single interferingsignal.

$$V_n = 0.3\cos(2\pi 109.985\,\text{MHz}\,t)$$

Determine the-

(i) Frequency of the demodulated interfering signal

(ii) Peak phase and frequency deviations due to interfering signal;

(iii) Improvement in the voltage signal-to-noise ratio at the output of the demodulator compared to signal-to-noise ratio at the input.

[20 Marks]

(c) Two sequences are defined as

$$x[n] = \begin{cases} 1, & 0 \le n \le 4 \\ 0, & \text{otherwise} \end{cases} \text{ and } h[n] = \begin{cases} \alpha^n, & 0 \le n \le 6 \\ 0, & \text{otherwise} \end{cases}$$

Where α is +ve. Find $x[n] * h[n]$.

[20 Marks]

© All rights reserved by Thinkcell Learning Solutions Pvt. Ltd. No part of this booklet may be reproduced or utilized in any form without the written permission.

7.

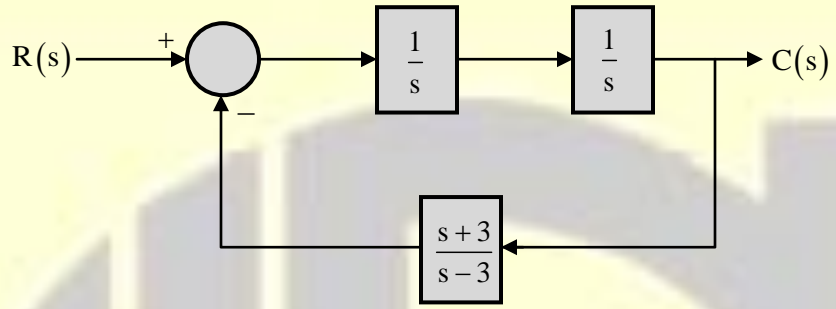

(a) A feedback system is shown in the figure below. Using Nyquist stability criterion, determine-

(i) the number of closed-loop poles of the system in the right half s-plane;

(ii) the closed-loop stability of the system.

[20 Marks]

(b) A synchronous generator, capable of developing 500 MW of power, operates at a power angle of 8°. By how much can the input shaft power be increased suddenly without loss of stability?

[20 Marks]

(c) A buck-boost regulator has an input voltage of 6V. This produces an output voltage of 15V while supplying an average load current of 0.5A. The converter is operated at a frequency of 20 kHz. If the inductance and capacitance of the converter are 250 μH and 440 μF, then determine the duty cycle, ripple current of inductor and ripple voltage of filter capacitor. Draw the waveforms and derive the relationship used for computing ripple in voltage and current.

[20 Marks]

8. **(a)** Design a state feedback controller for the linear system described by the following equations:

$$3\dot{x}_1 + 250x_2 = 500u$$
$$\dot{x}_2 - 500x_1 + 10x_2 = 0$$

x_1 and x_2 are state variables and u is the input. Design specifications are 20% overshoot and settling time of 5 sec for a step input. Settling time is given for 2% tolerance band.

[20 Marks]

© All rights reserved by Thinkcell Learning Solutions Pvt. Ltd. No part of this booklet may be reproduced or utilized in any form without the written permission.

(b) For a simple four-bus system, the line admittances are given below:

Bus code	Admittance
1 – 2	2 – j8
1 – 3	1 – j4
2 – 3	0.666 – j2.664
2 – 4	1 – j4
3 – 4	2 – j8

The schedule of active and reactive power is given below:

Bus	P_i	Q_i	V_i	Remarks
1	–	–	1.04	Slack
2	0.5	0.2	–	PQ
3	0.4	0.3	–	PQ
4	0.3	0.1	–	PQ

Assuming a flat voltage start, determine the voltage at the end of first iteration using Gauss-Seidel method. Take $\alpha = 1.6$ (α is acceleration factor).

[12 Marks]

(c)

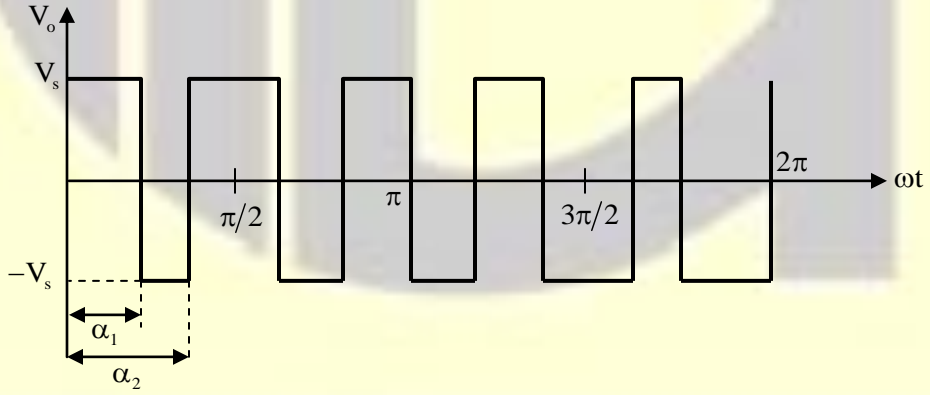

A single-phase full-bridge bipolar PWM inverter employs selective harmonic elimination method. The output voltage waveform of the inverter is shown in the figure below. For $\alpha_1 = 23.62°$ and $\alpha_2 = 33.30°$, find the amplitude of 7th, 9th and 11th harmonics:

[20 Marks]

© All rights reserved by Thinkcell Learning Solutions Pvt. Ltd. No part of this booklet may be reproduced or utilized in any form without the written permission.